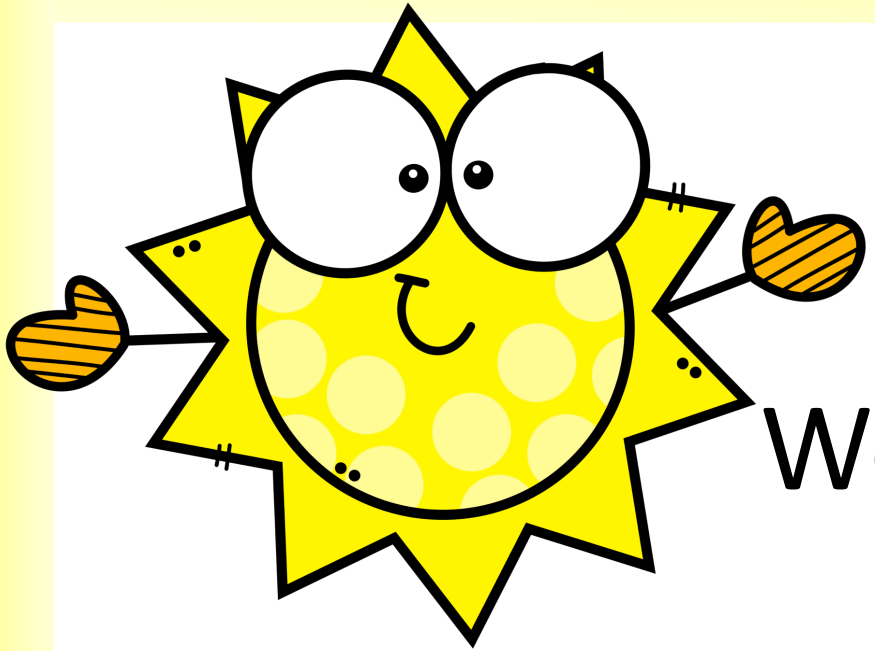

Welke som klopt?

Gebruik het kaartje

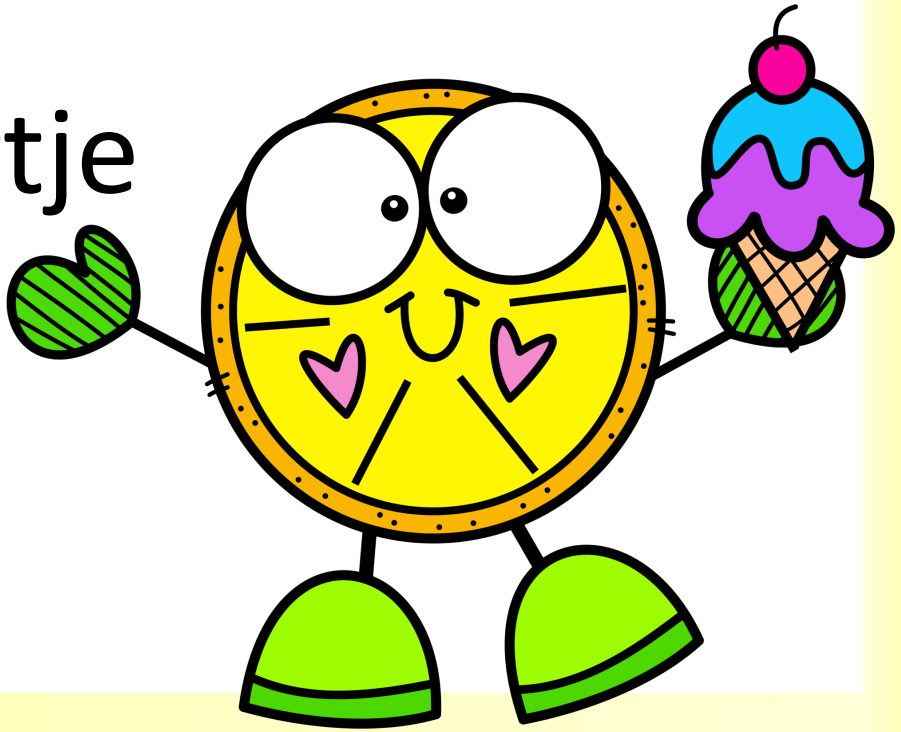

3 + 6 = 10

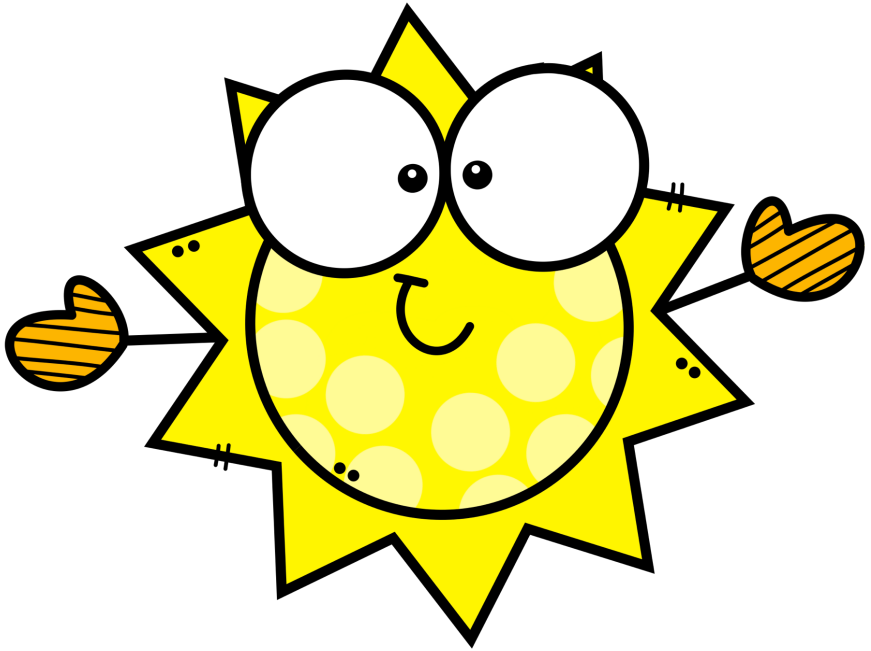

4 + 6 = 10

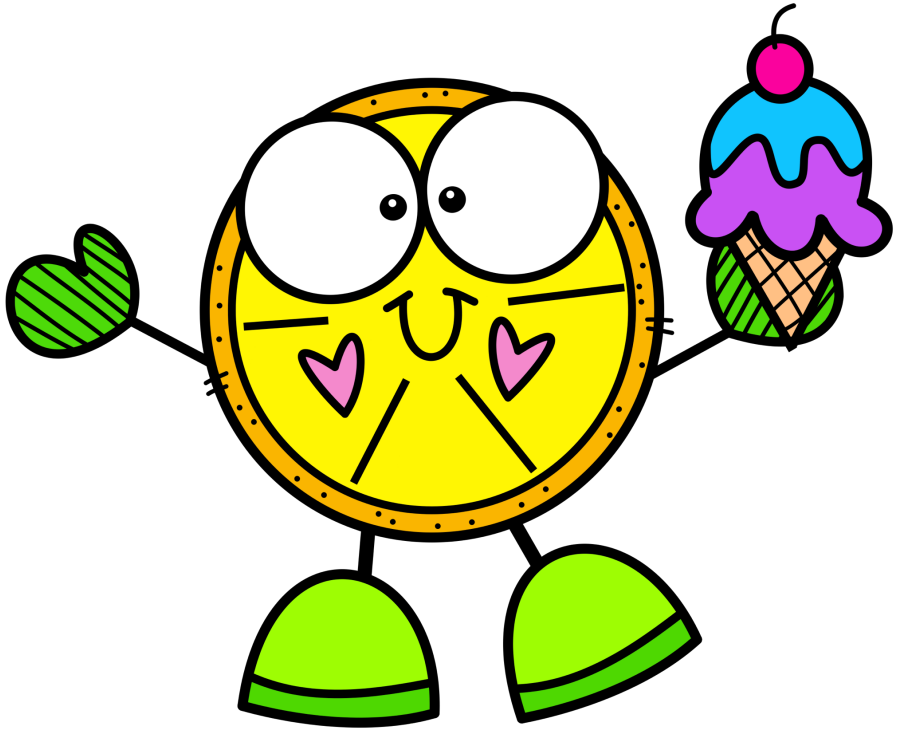

JufMich

3 + 5 = 9

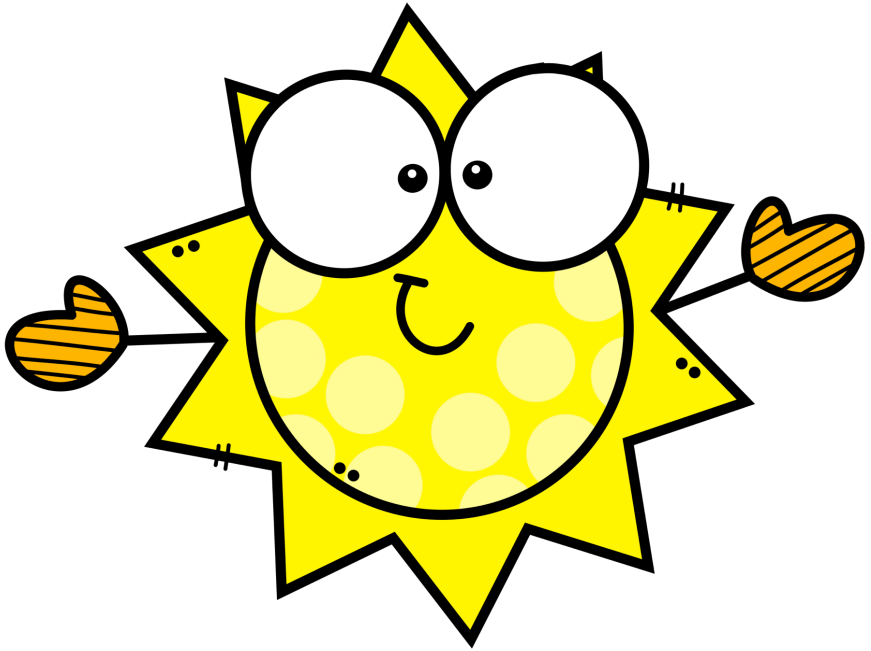

3 + 5 = 8

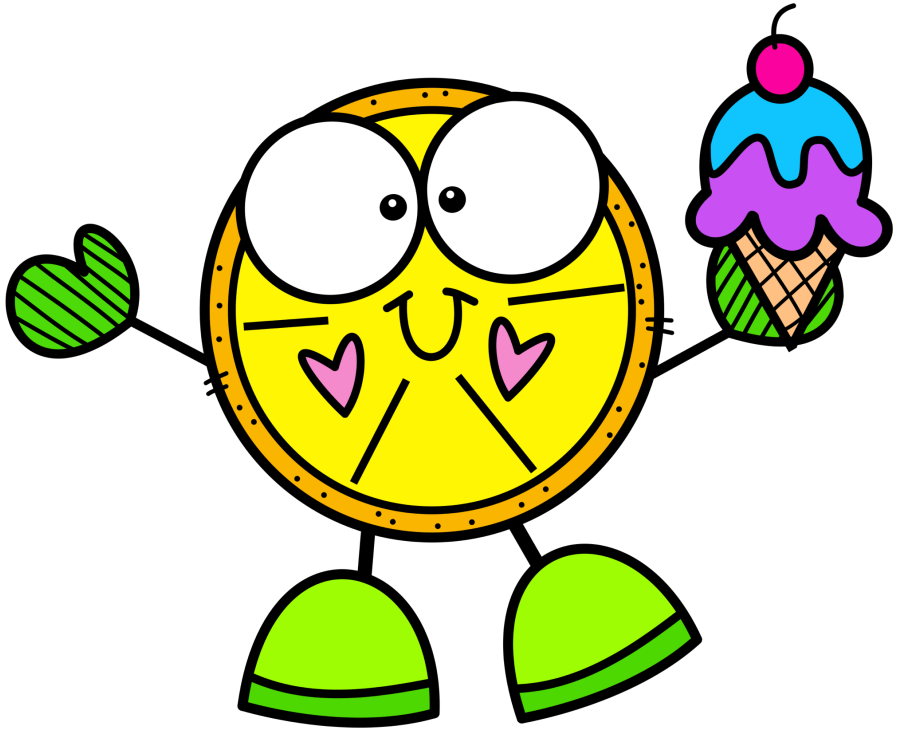

JufMich

8 – 5 = 3

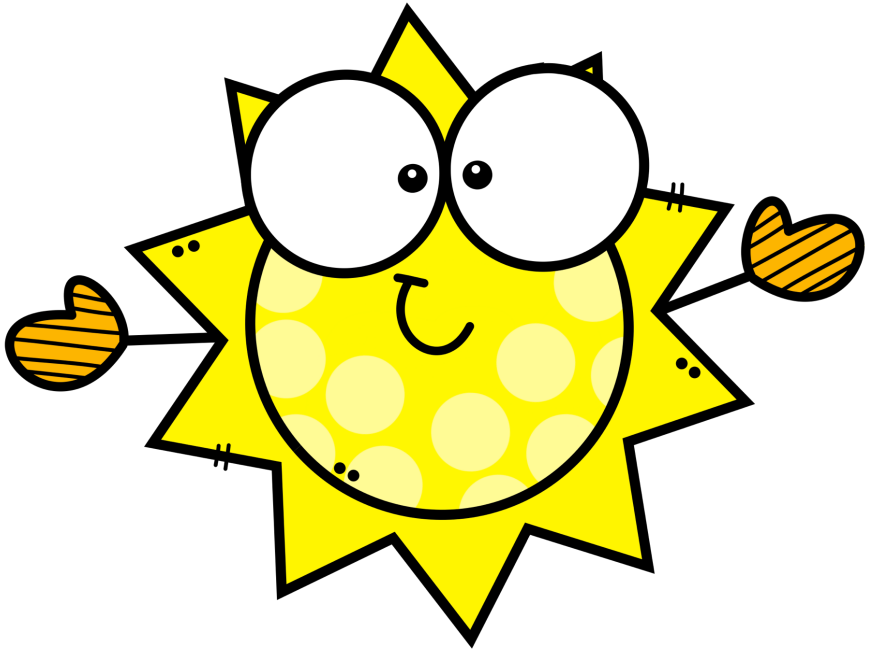

8 – 3 = 6

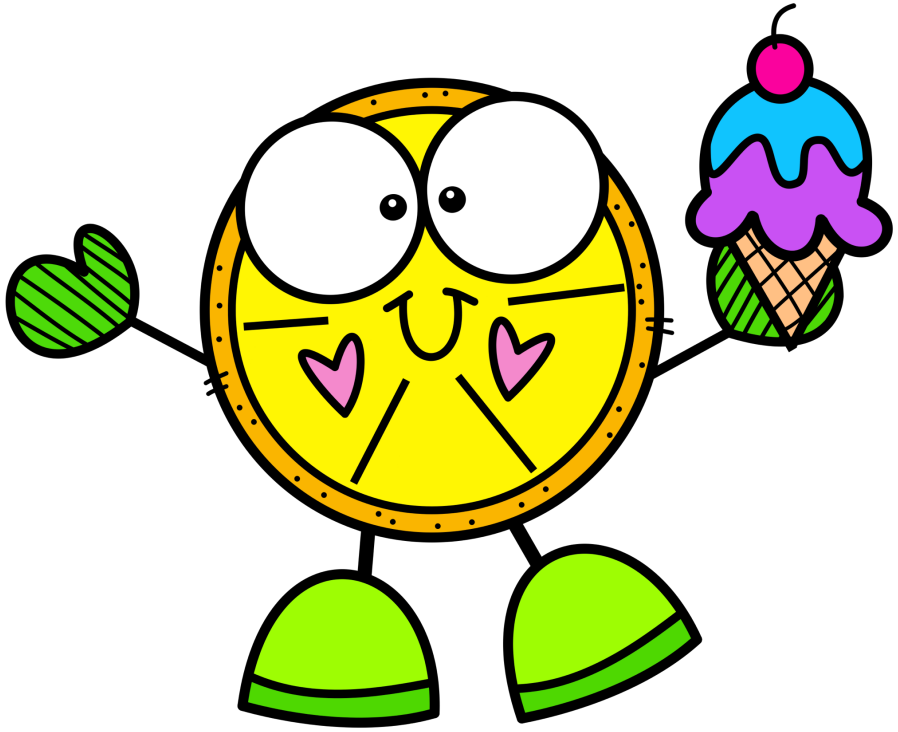

JufMich

10 – 3 = 7

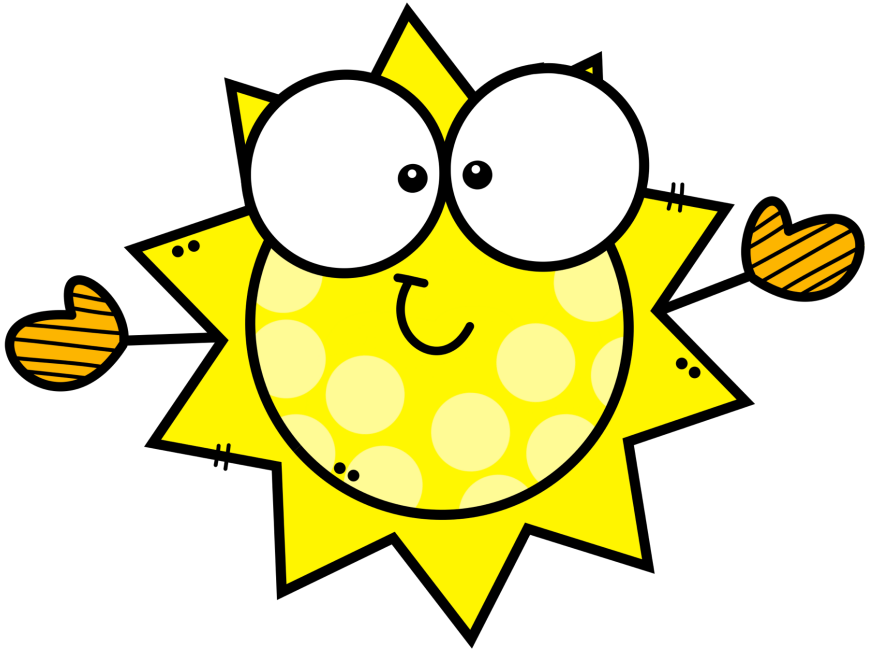

7 – 4 = 2

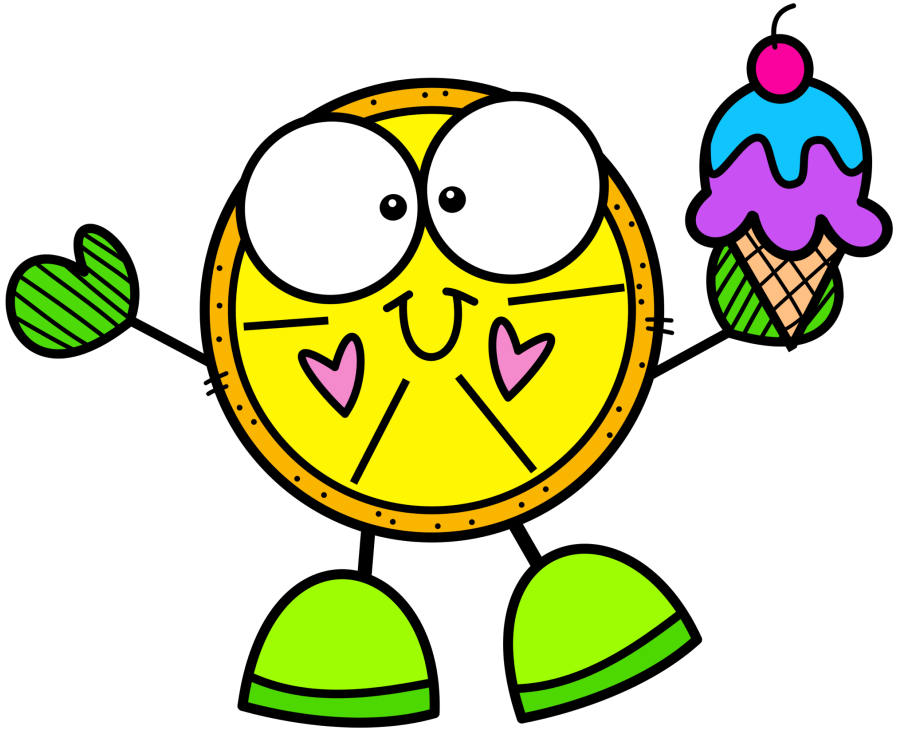

JufMich

4 + 4 = 9

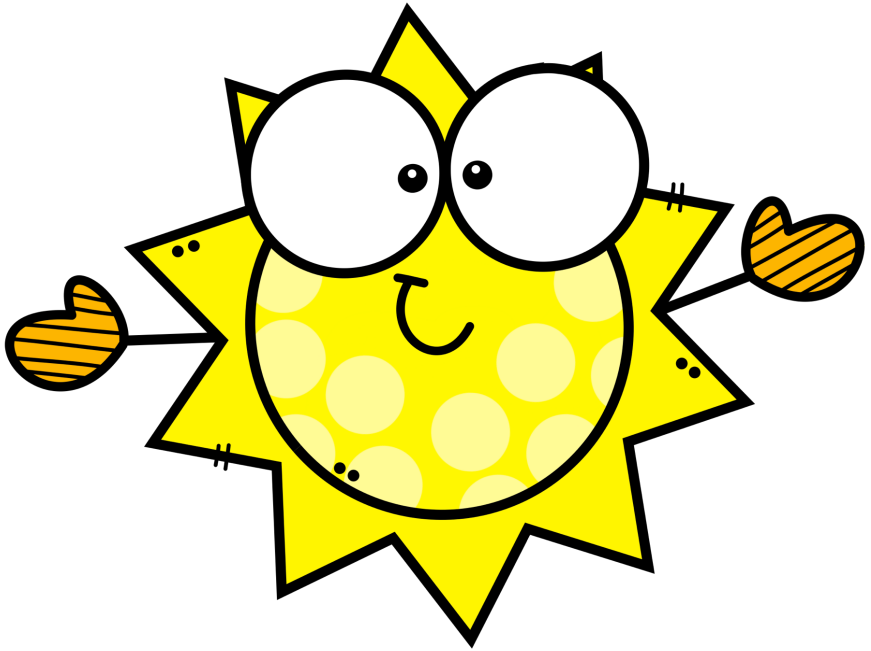

3 + 3 = 6

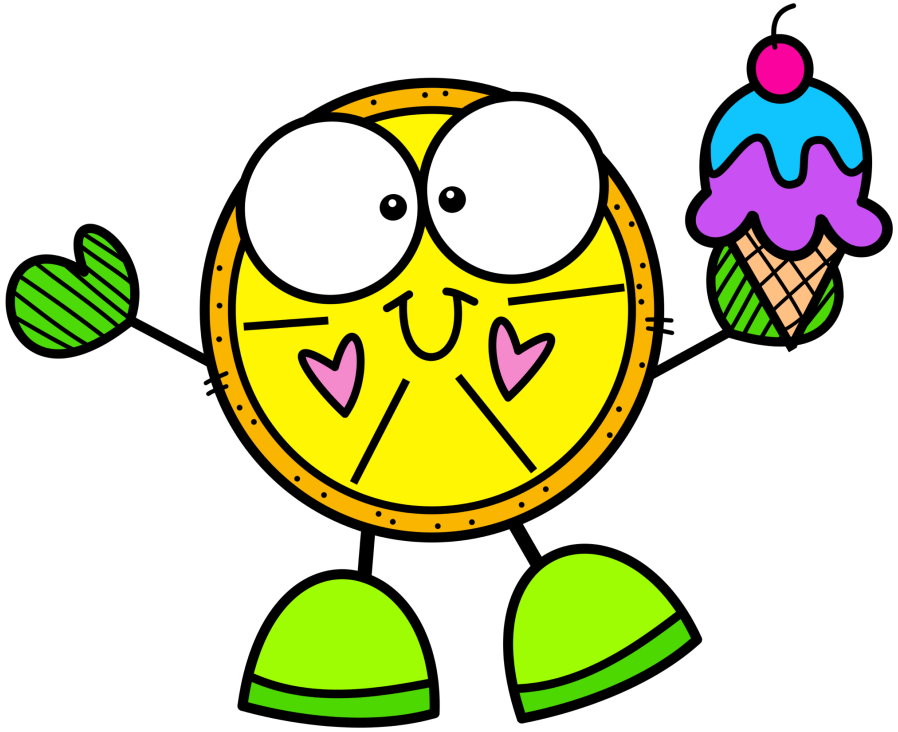

JufMich

7 – 5 = 2

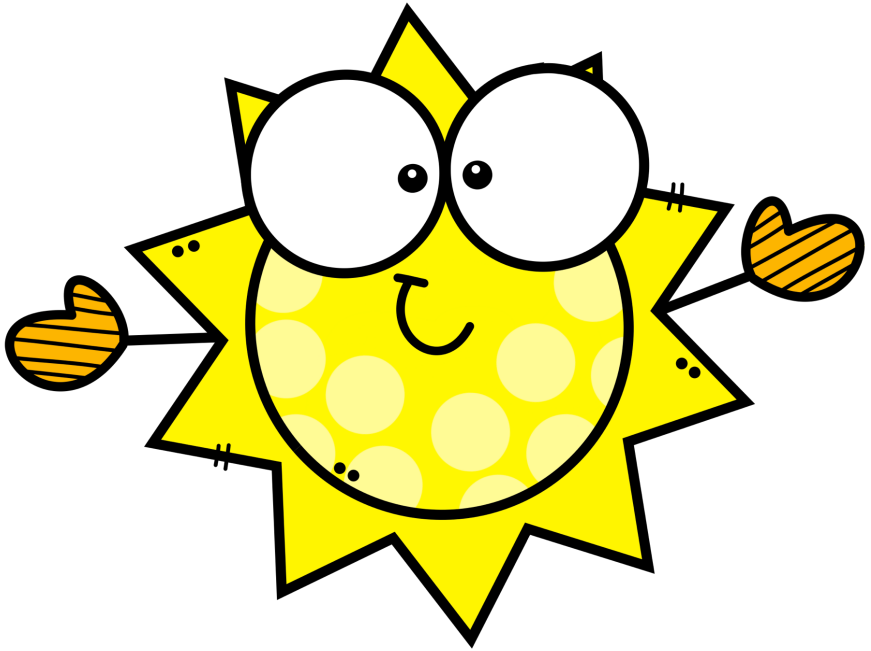

5 – 3 = 3

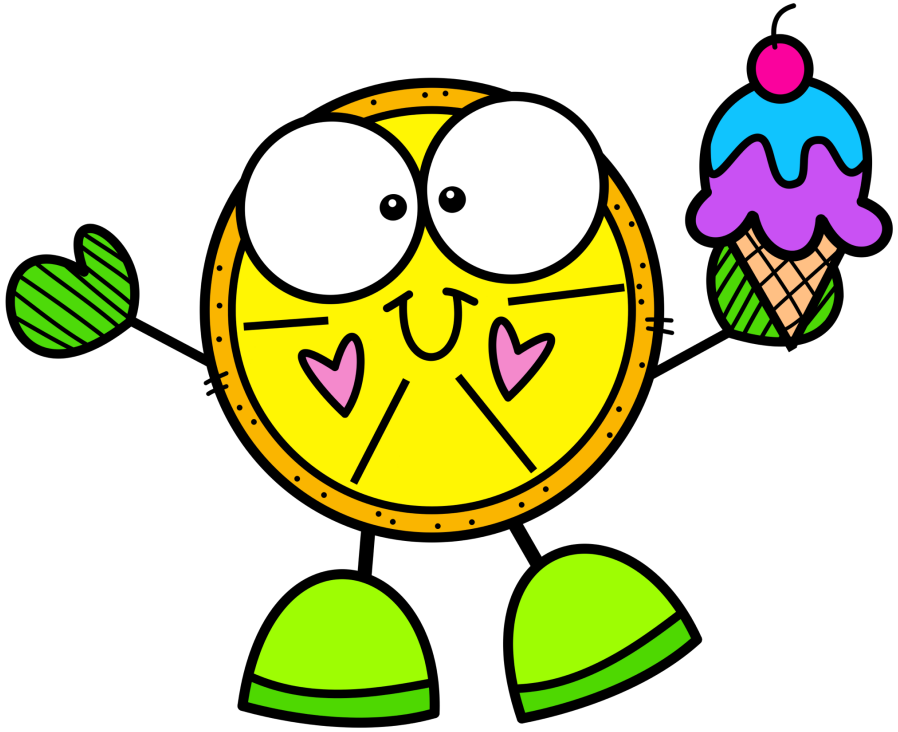

JufMich

3 + 6 = 8

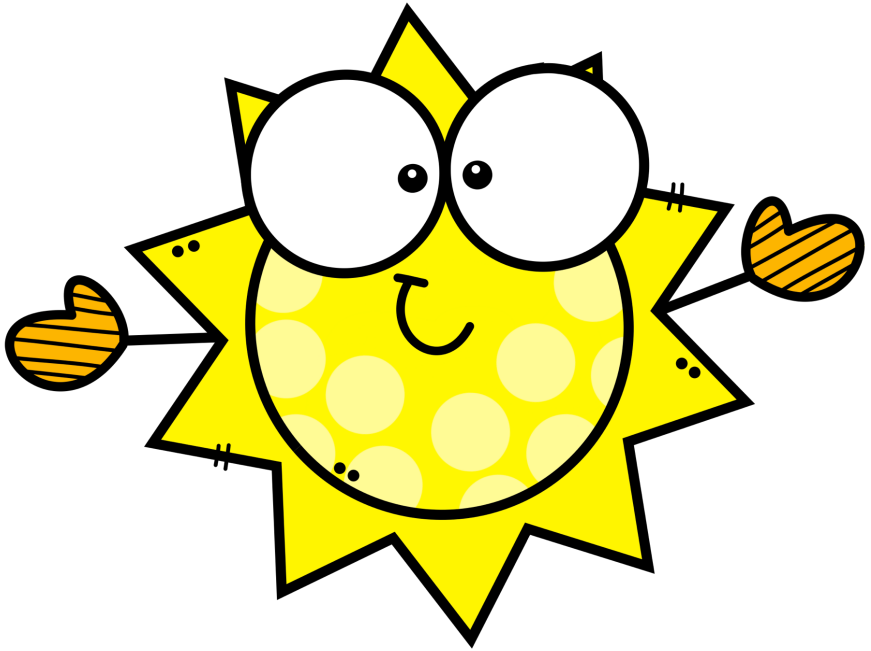

4 + 5 = 9

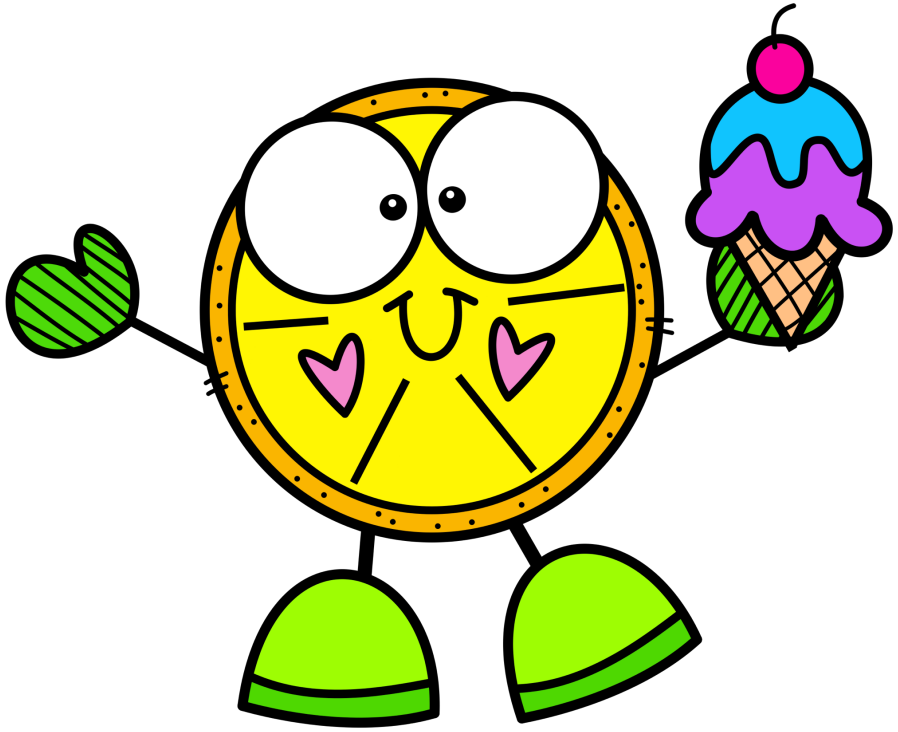

JufMich

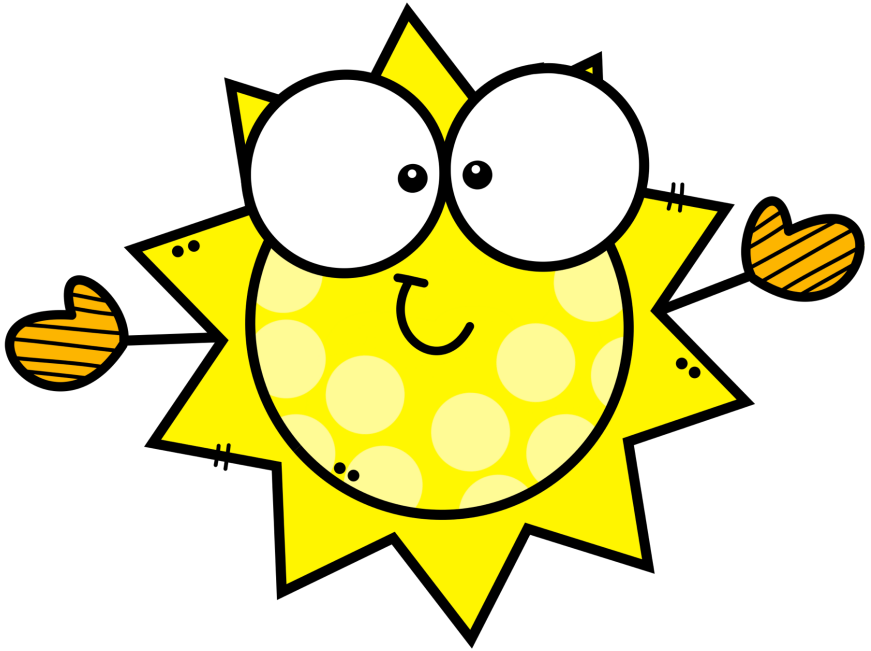

2 + 8 = 10

10 – 7 = 2

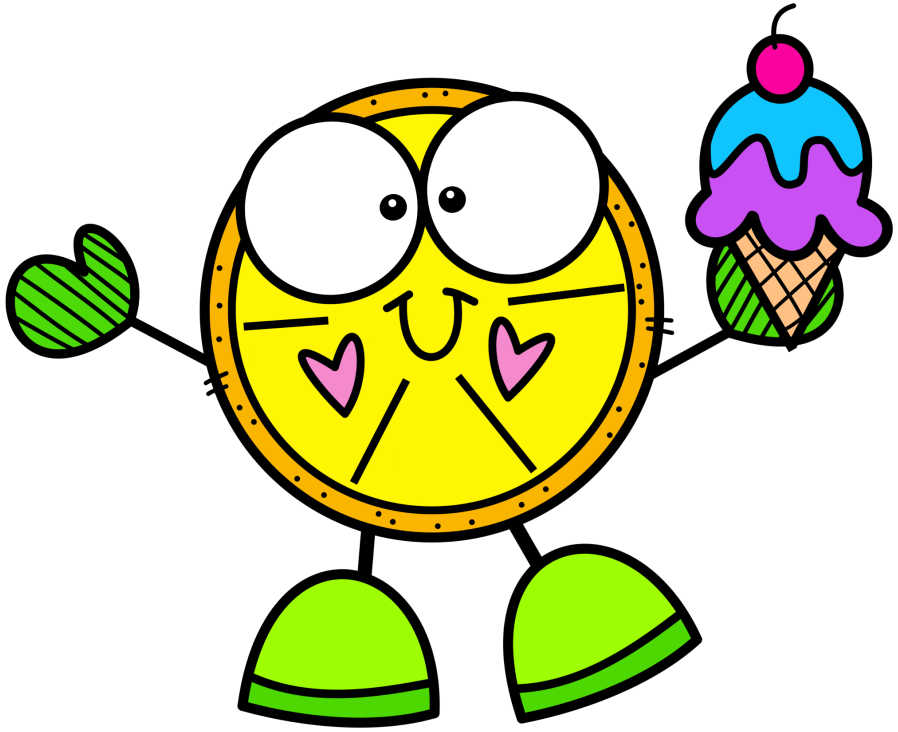

JufMich

9 – 7 = 3

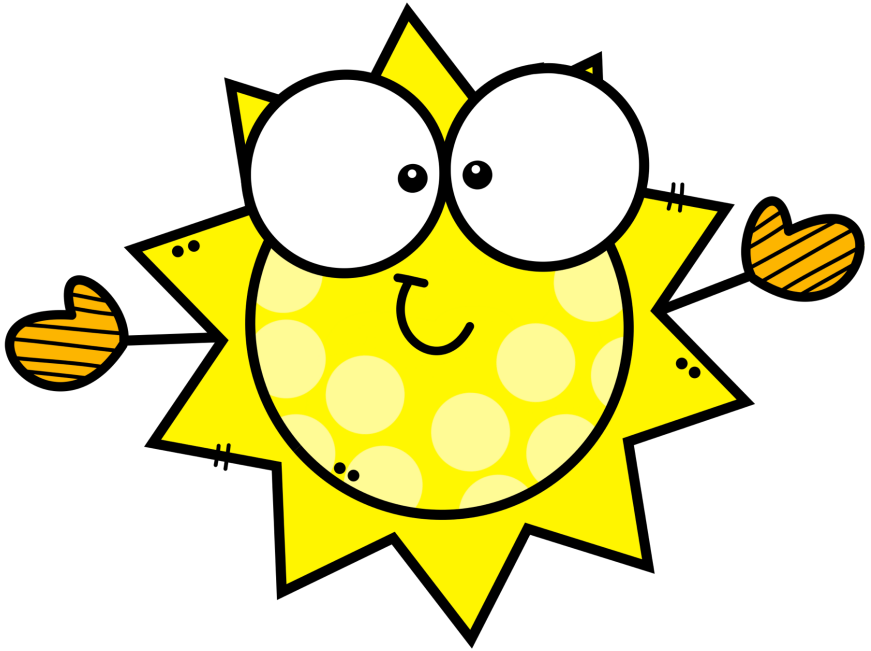

9 – 7 = 2

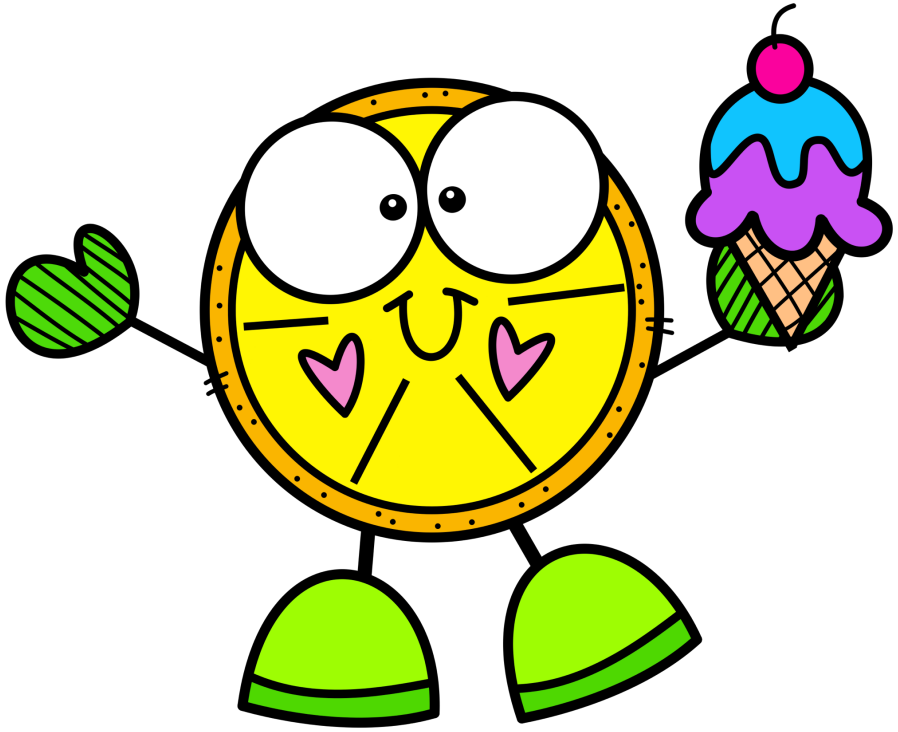

JufMich

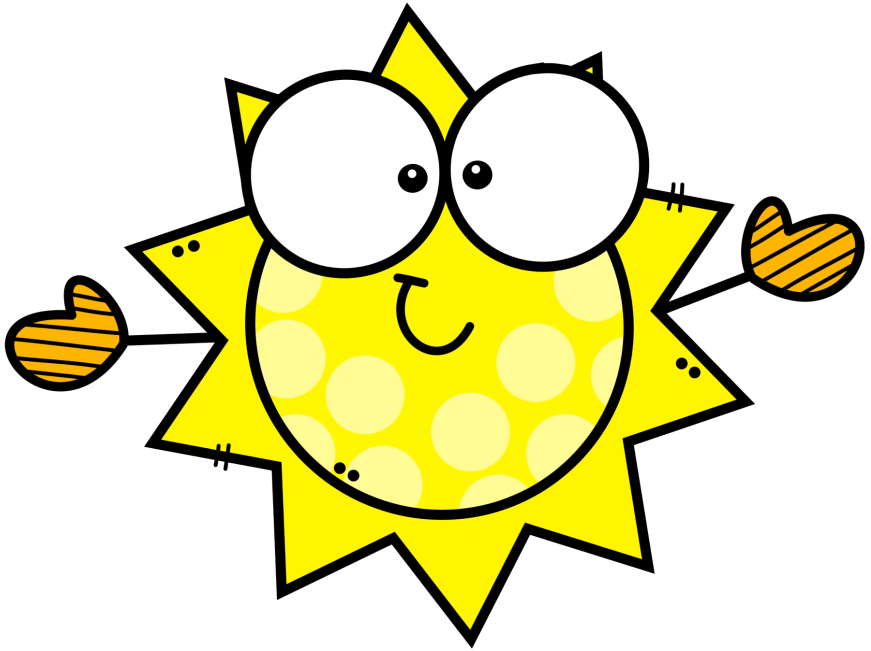

2 + 6 = 9

9 – 7 = 2

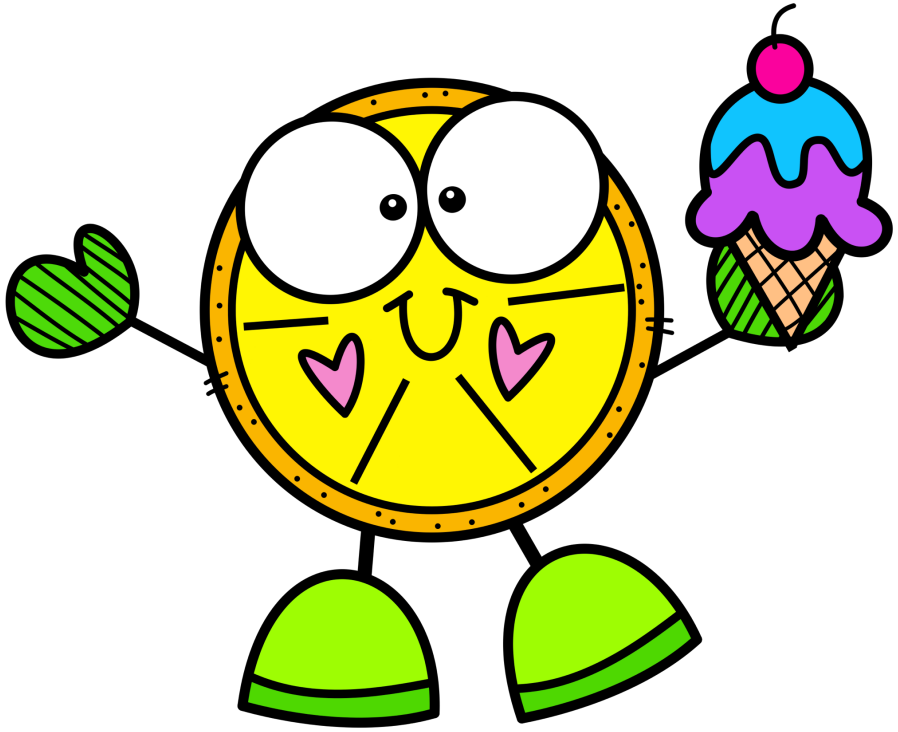

JufMich

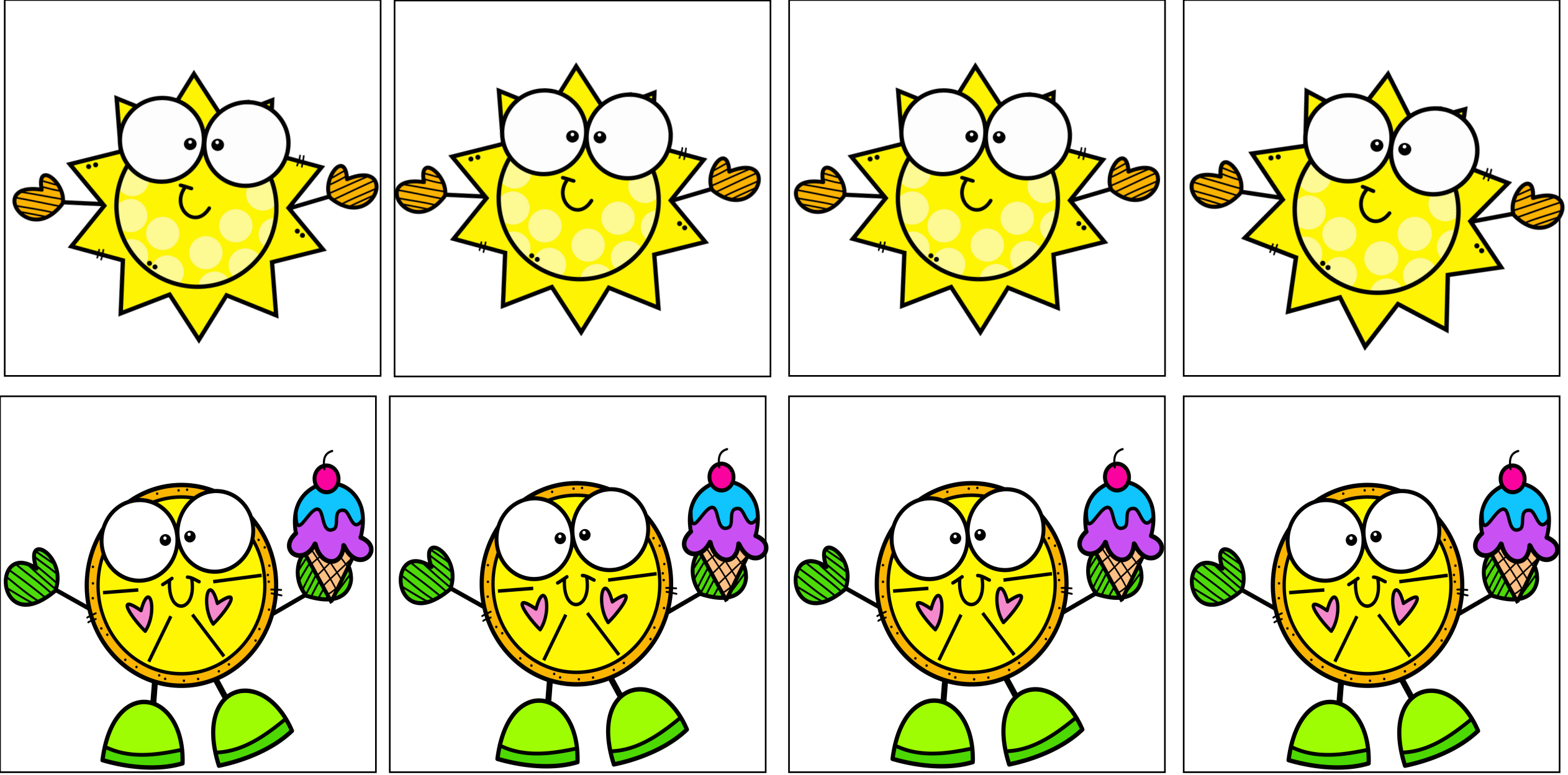