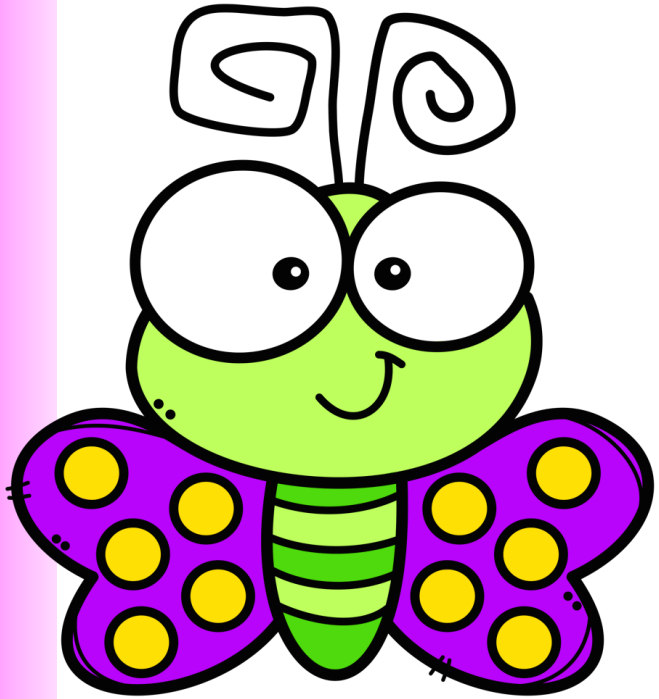

Welke som klopt?

Gebruik het kaartje

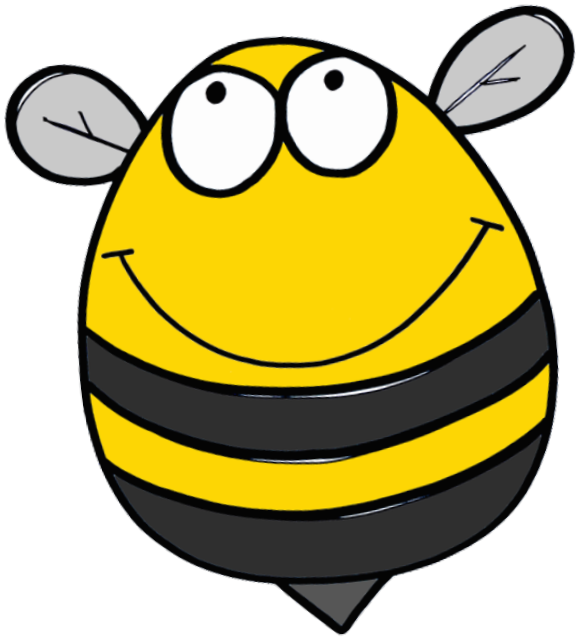

3 + 5 = 7

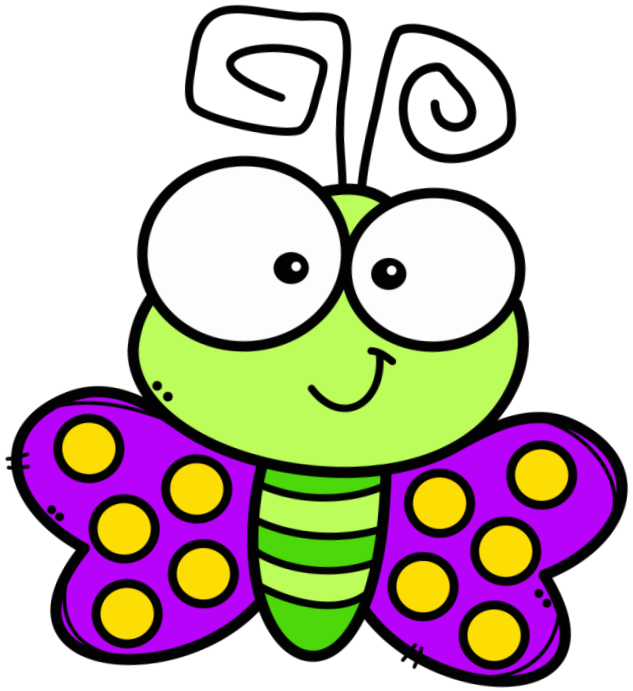

2 + 4 = 6

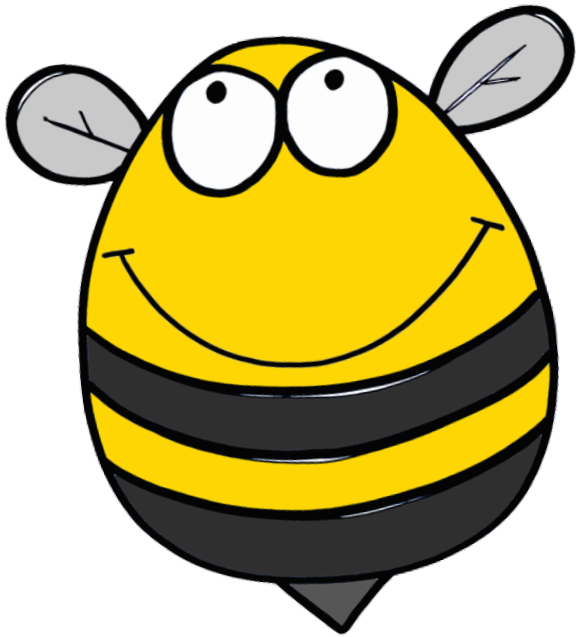

JufMich

6 + 4 = 10

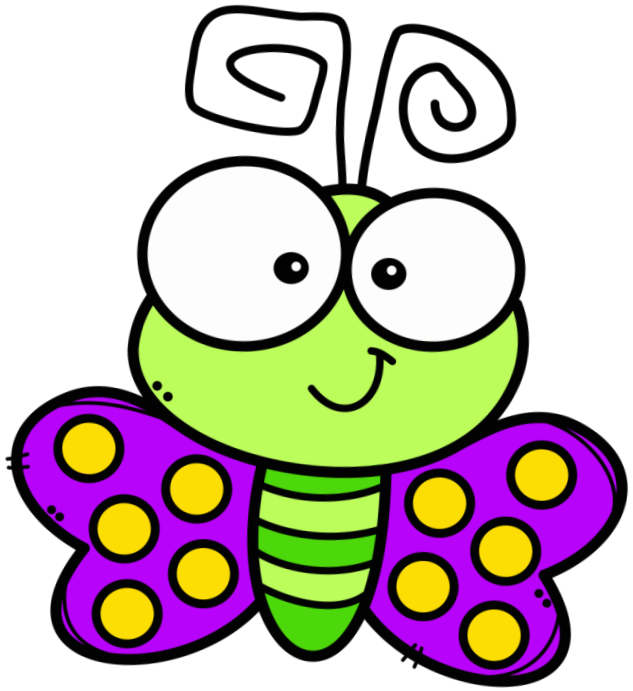

6 + 3 = 10

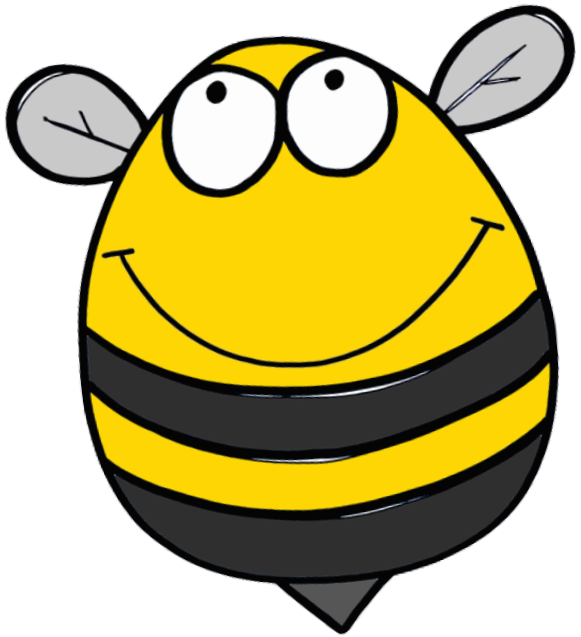

JufMich

9 – 8 = 2

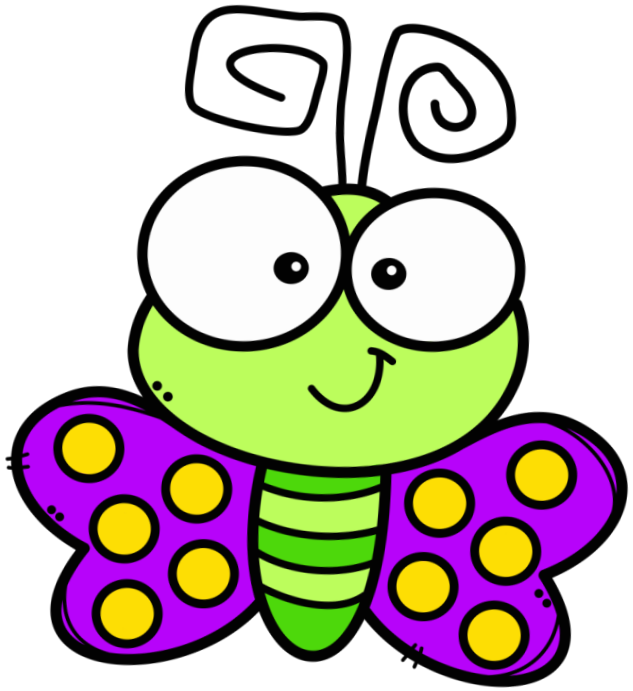

9 – 6 = 3

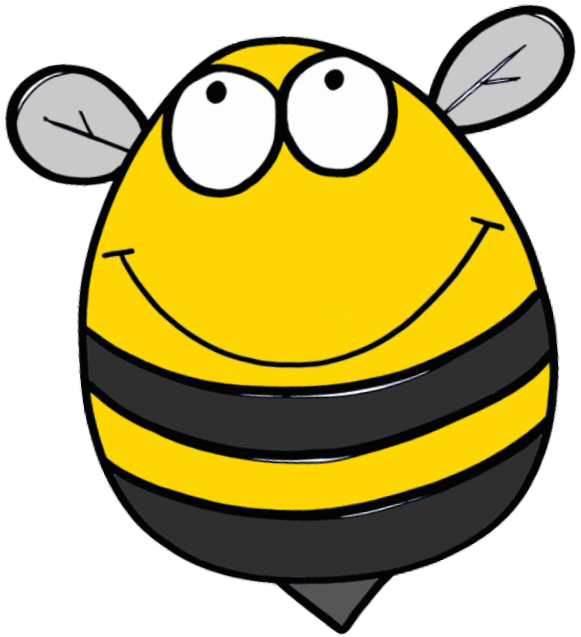

JufMich

2 + 7 = 9

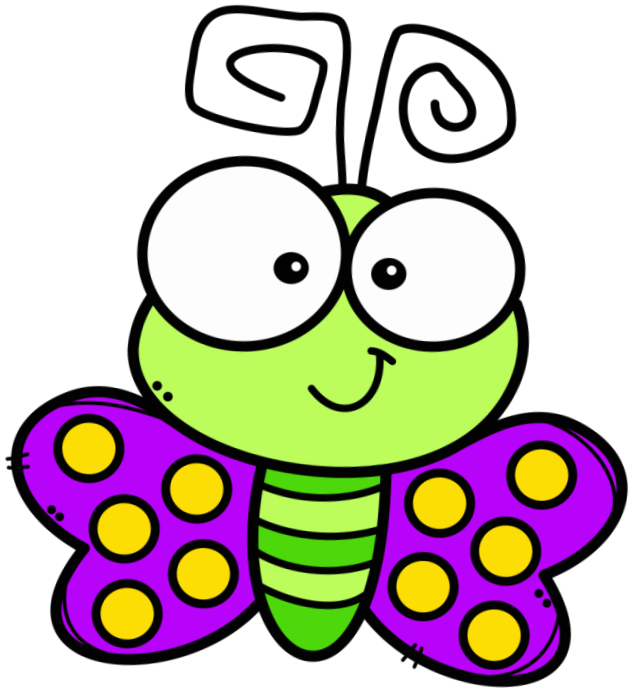

2 + 4 = 5

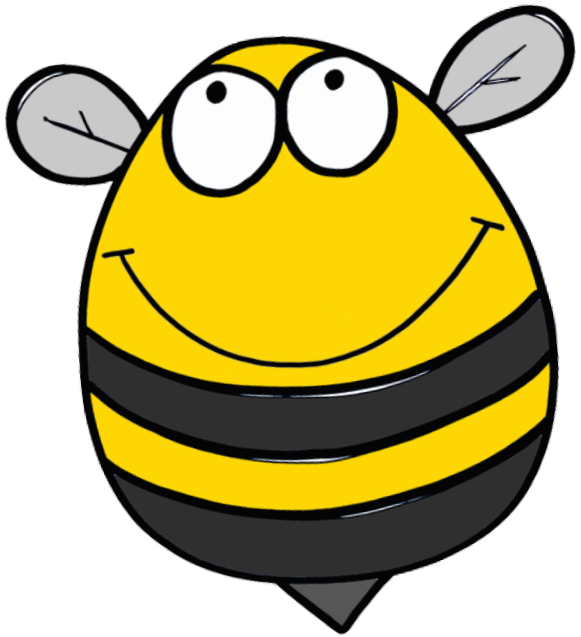

JufMich

6 – 5 = 1

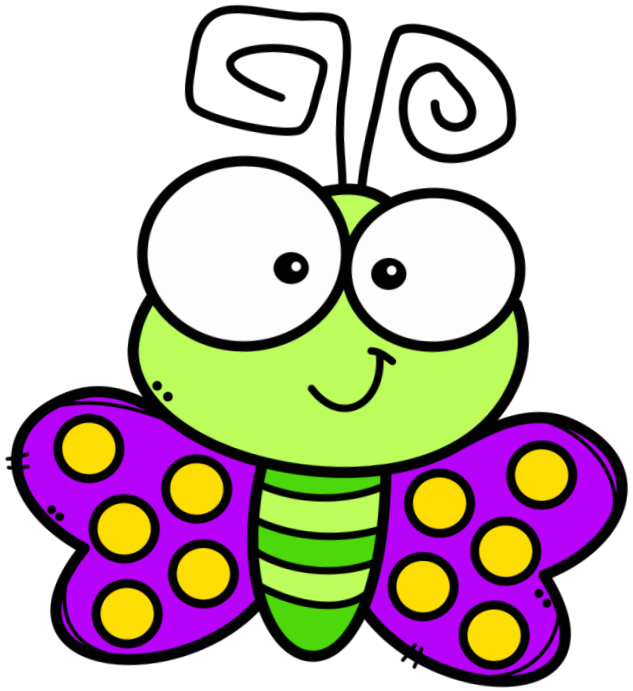

5 – 2 = 2

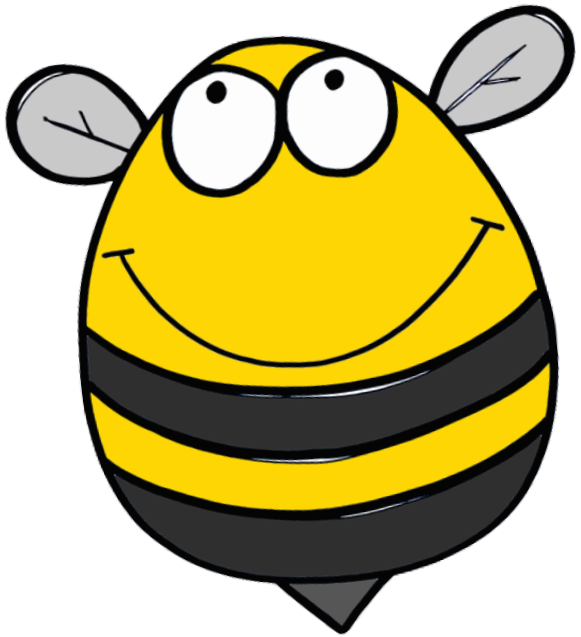

JufMich

3 + 6 = 10

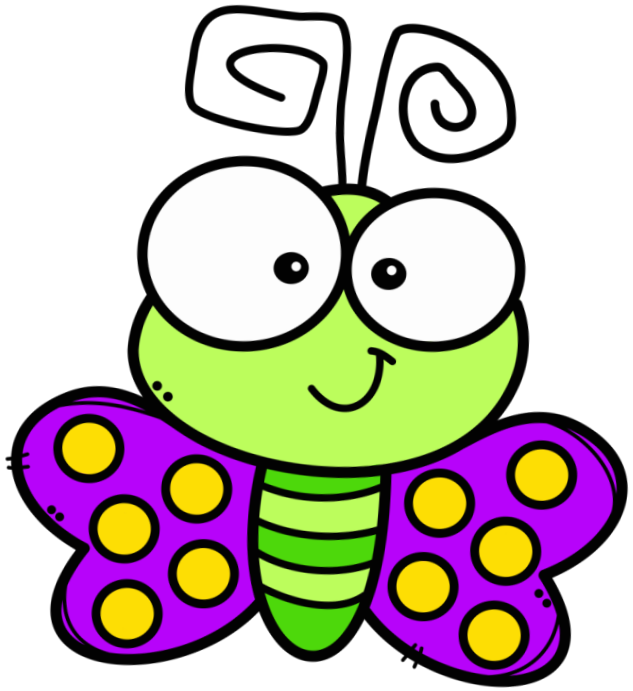

8 + 2 = 10

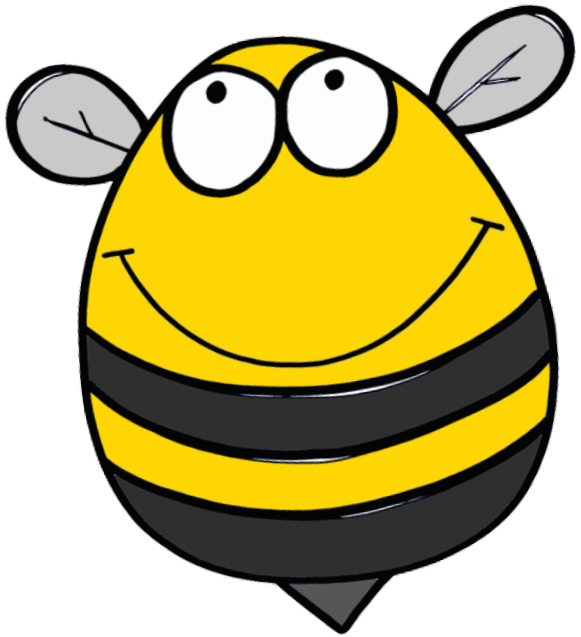

JufMich

2 + 5 = 8

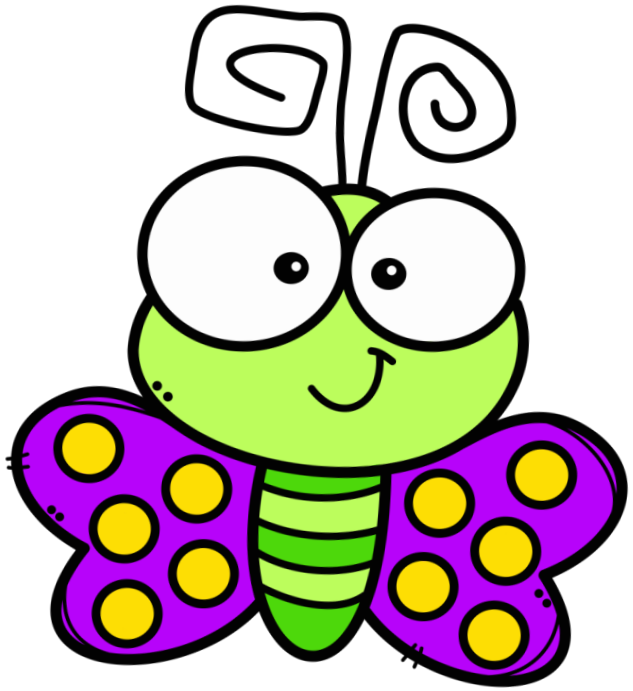

4 + 3 = 7

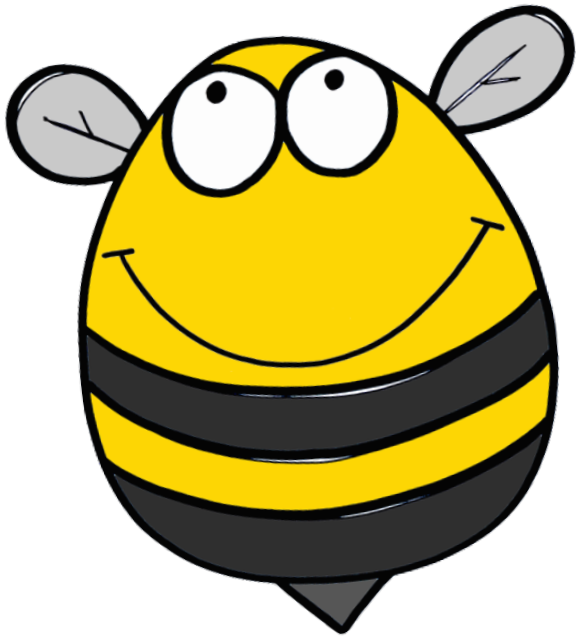

JufMich

10 – 9 = 1

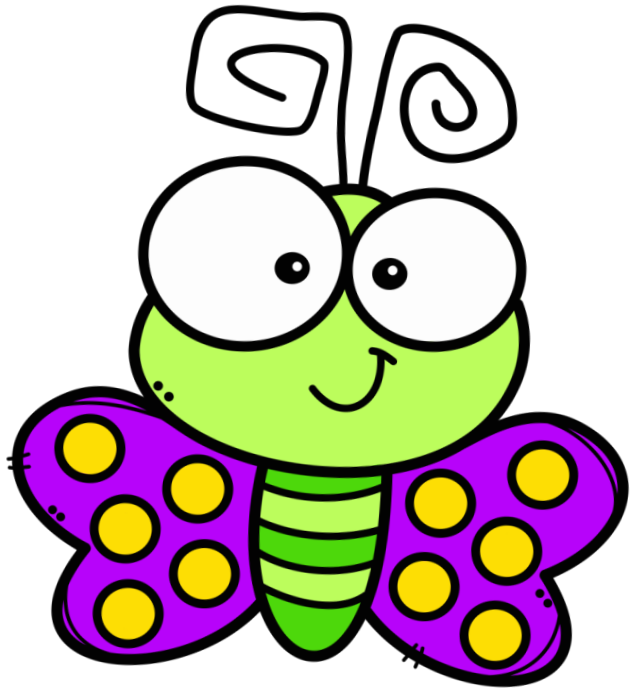

10 – 3 = 6

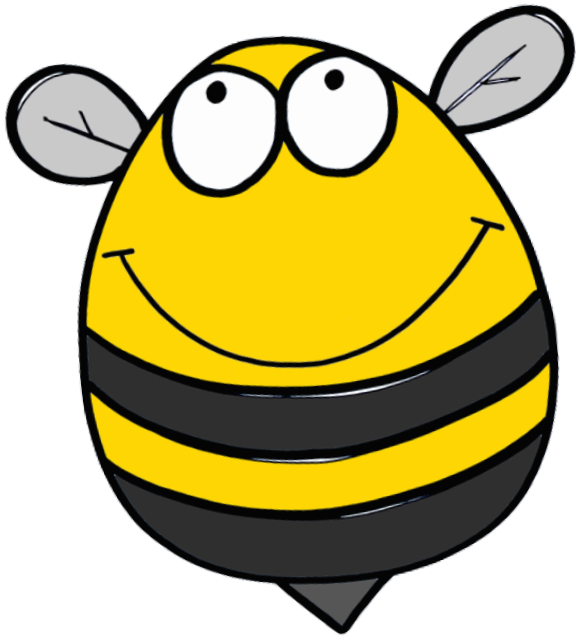

JufMich

7 – 4 = 4

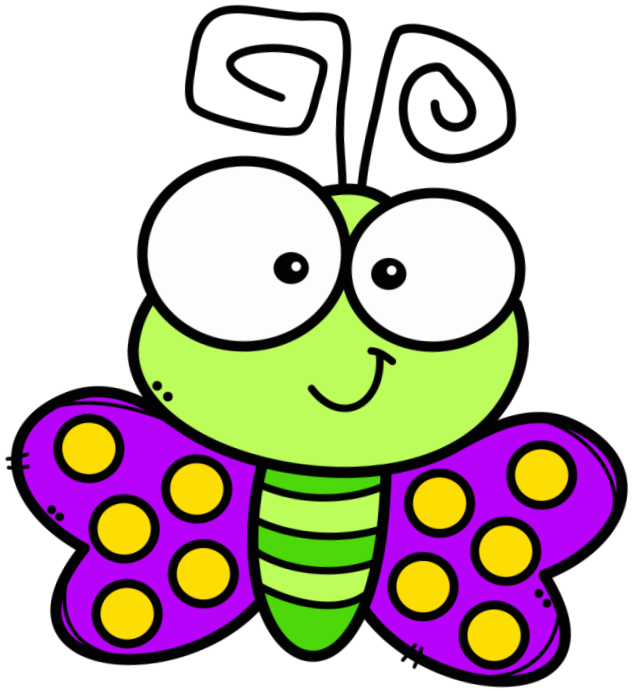

10 – 7 = 3

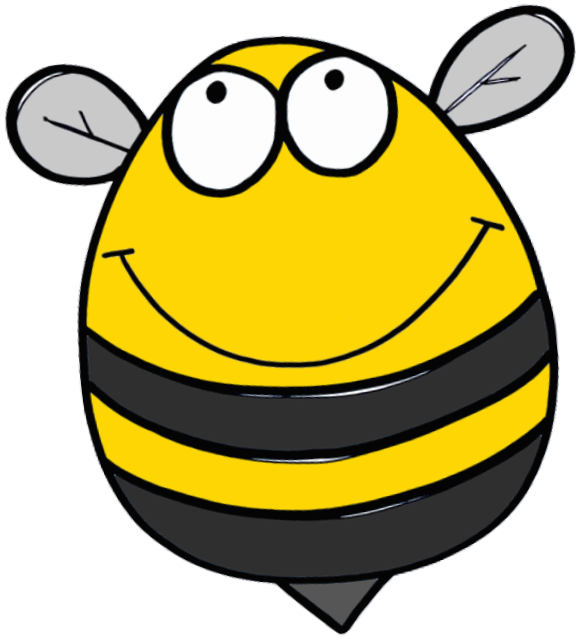

JufMich

1 + 3 = 5

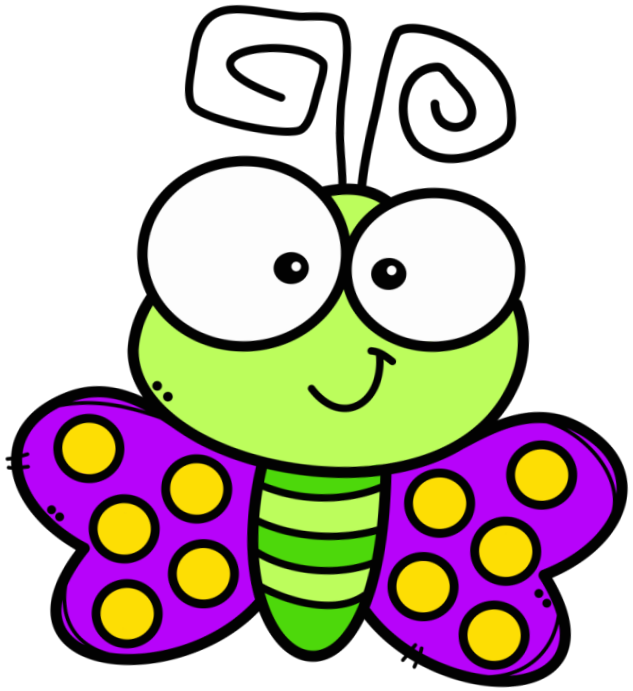

1 + 3 = 4

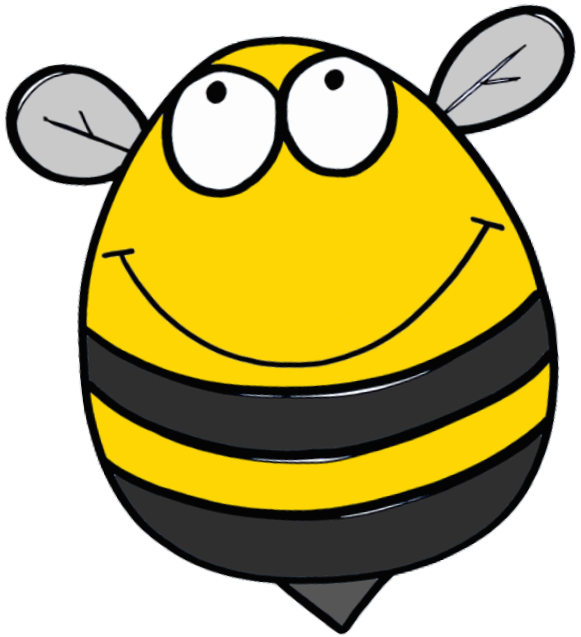

JufMich

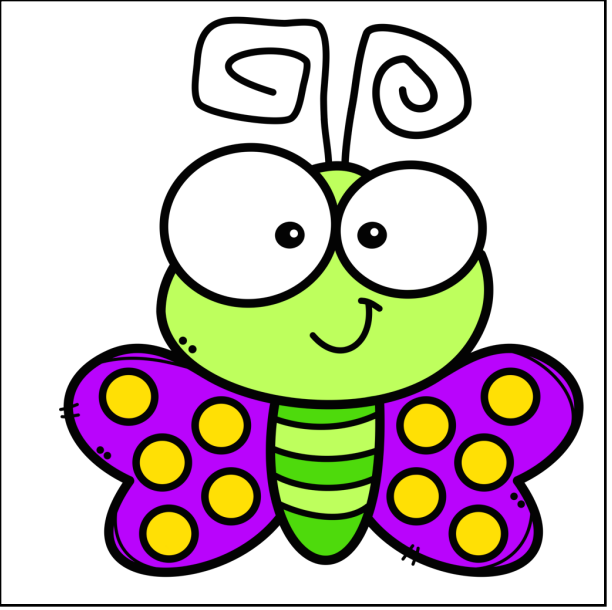
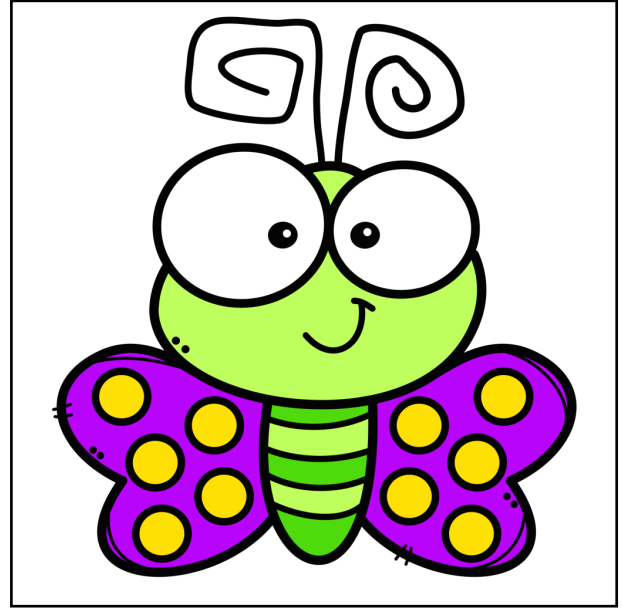
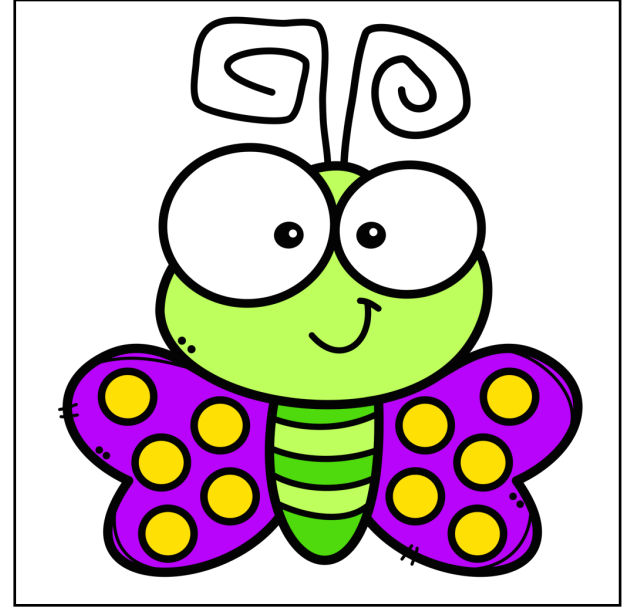
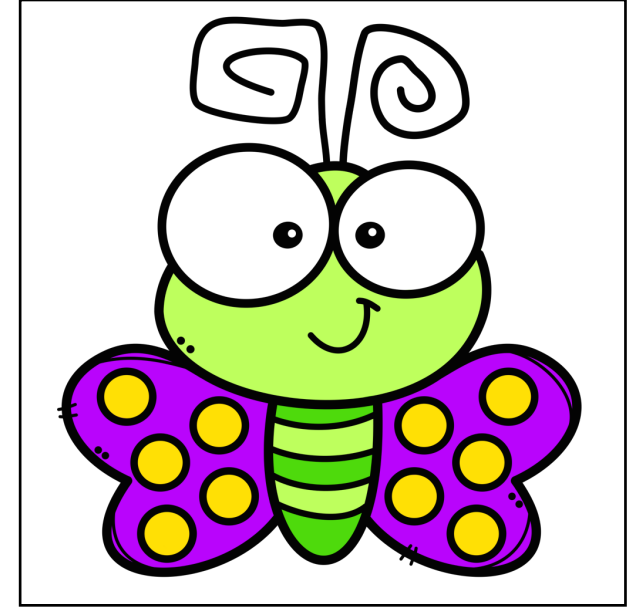
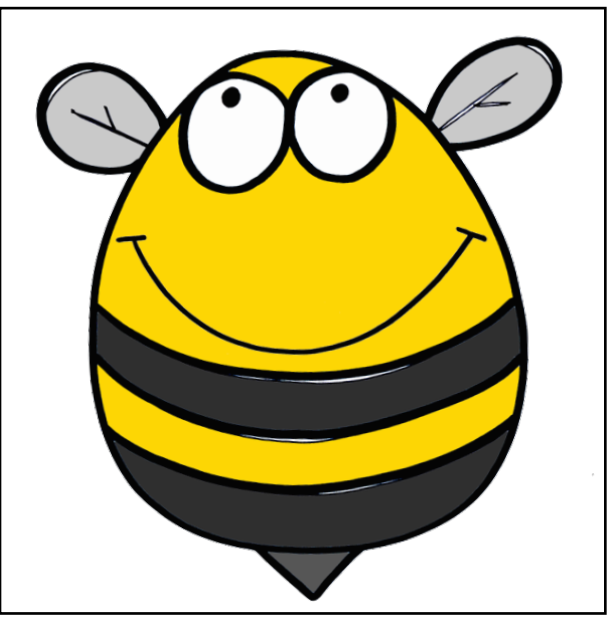
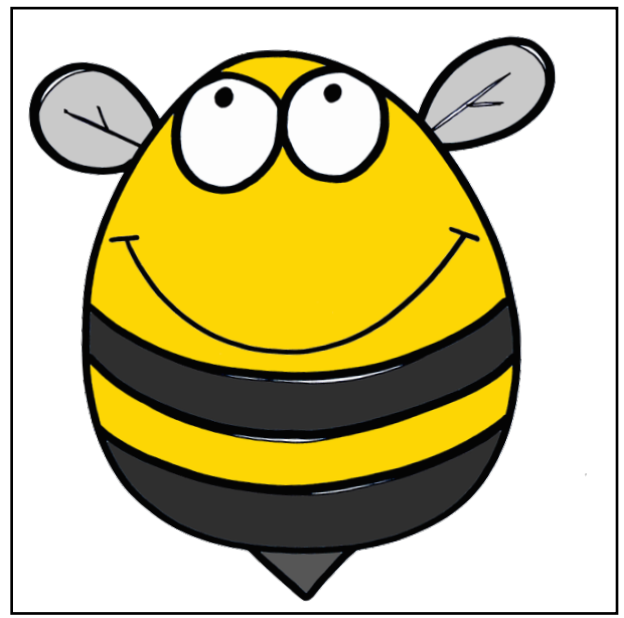
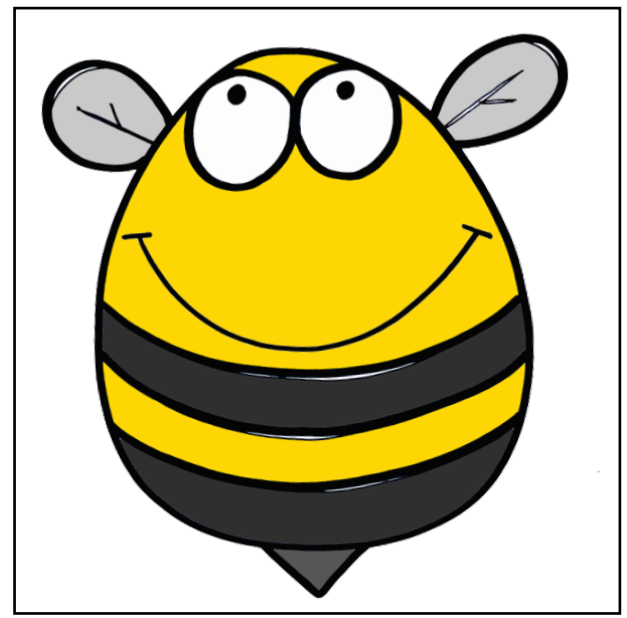
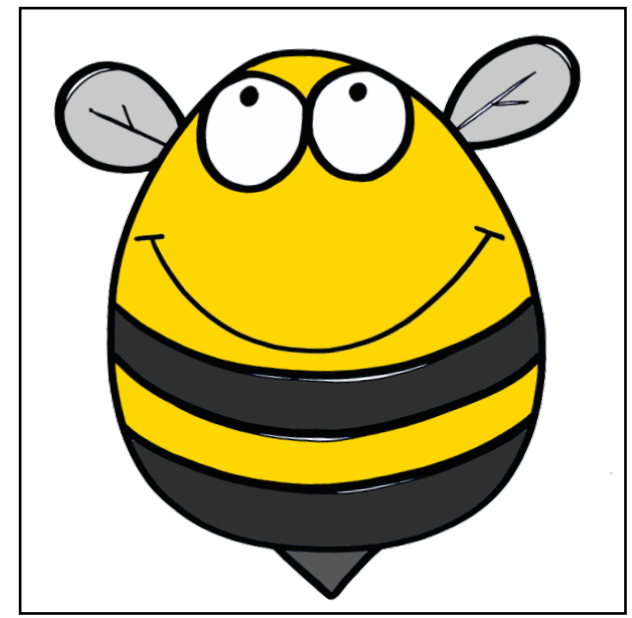