Naam:

Hoeveel is het plaatje waard?

5	10	4	6	2	9	8	3	15	7

Reken de som uit

	+		-		+		+		=
	-		+		-		+		=
	+		-		+		+		=
	+		-		-		+		=
	+		+		+		-		=
	+		-		-		+		=
	-		+		-		+		=
	-		+		+		-		=

JufMich