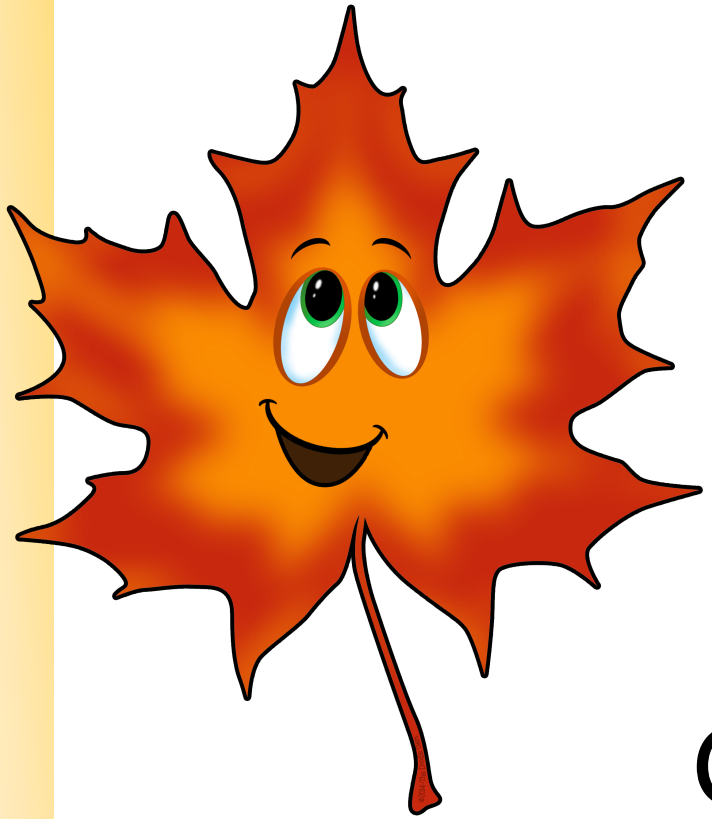

Welke som klopt?

Gebruik het kaartje

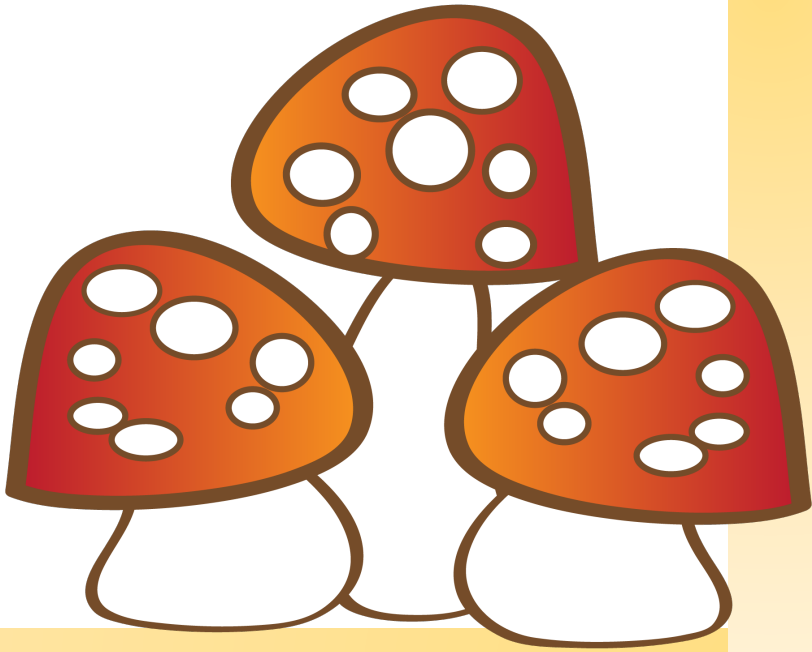

13 + 4 = 18

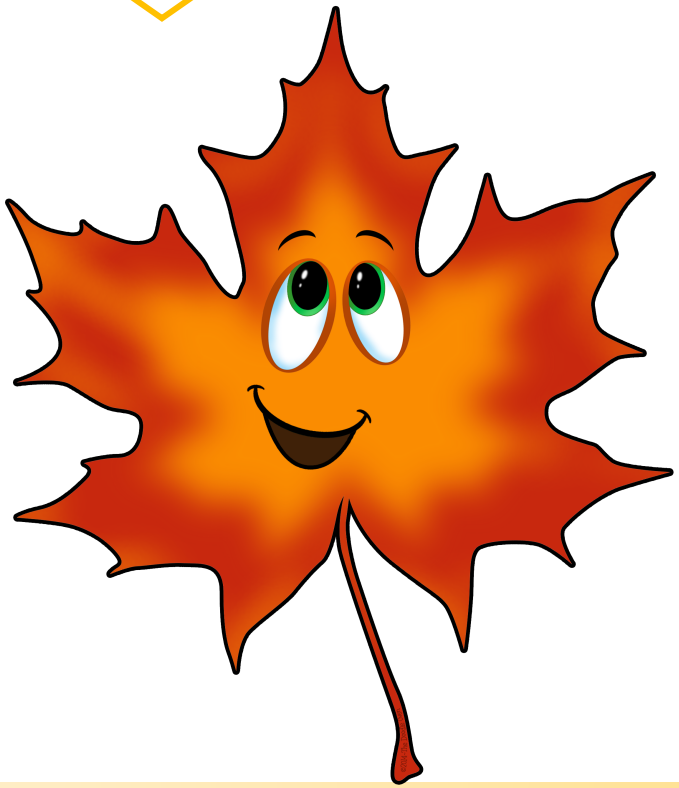

13 + 4 = 17

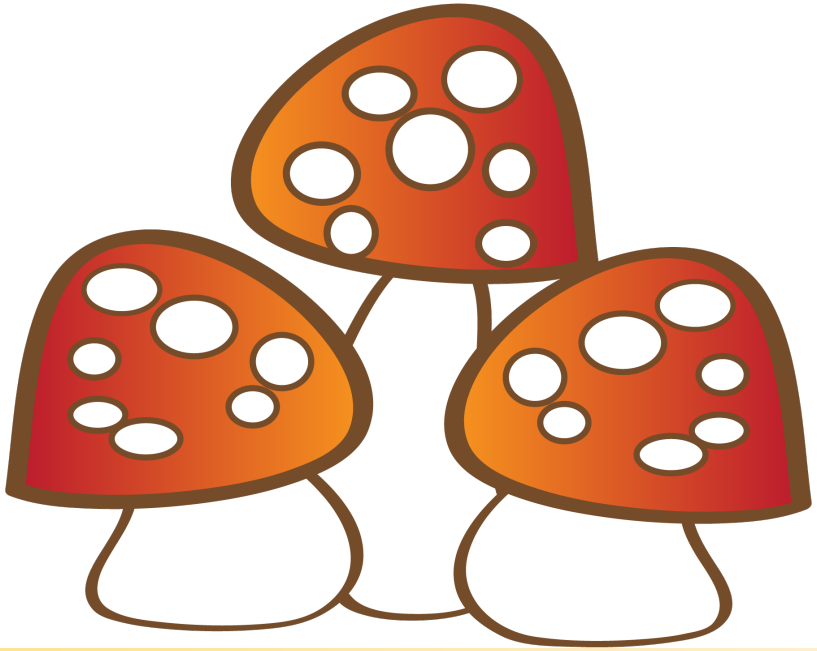

JufMich

20 – 10 = 10

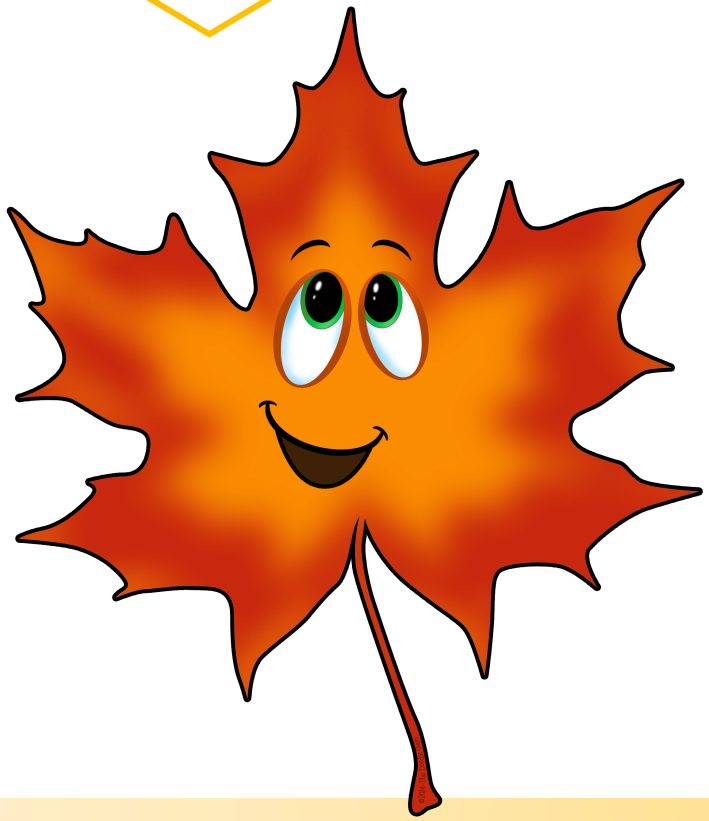

20 – 2 = 17

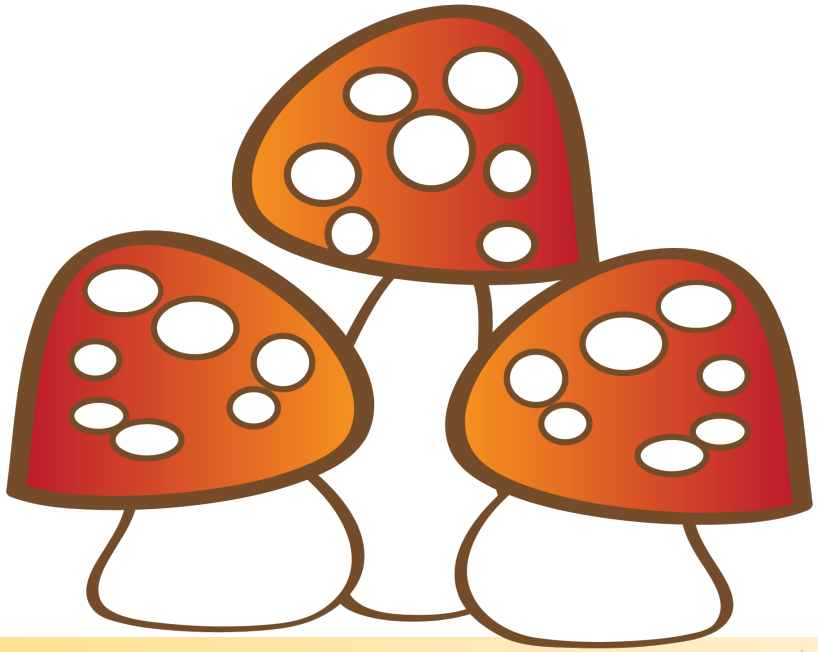

JufMich

11 + 4 = 16

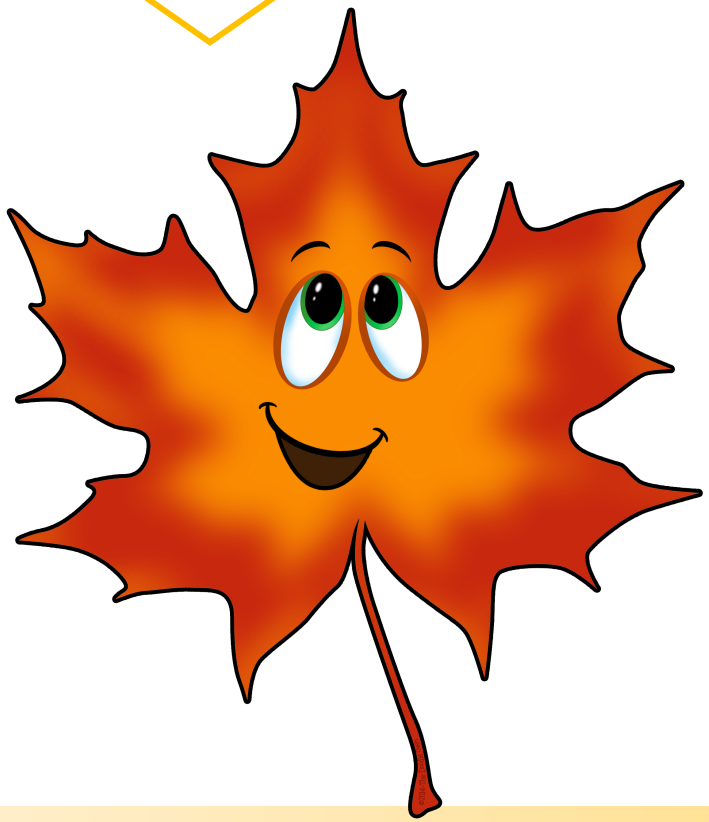

12 + 4 = 16

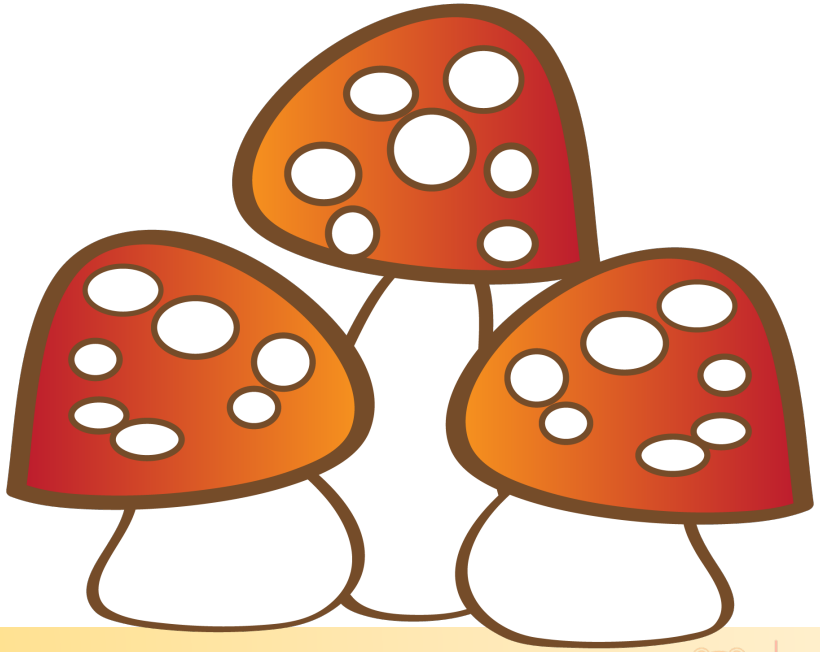

JufMich

14 – 4 = 9

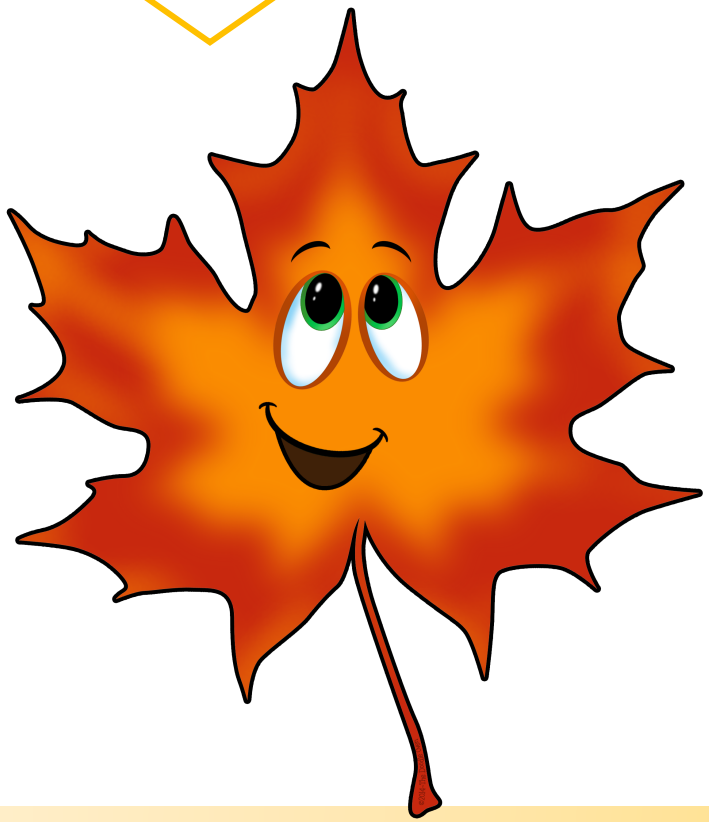

14 – 4 = 10

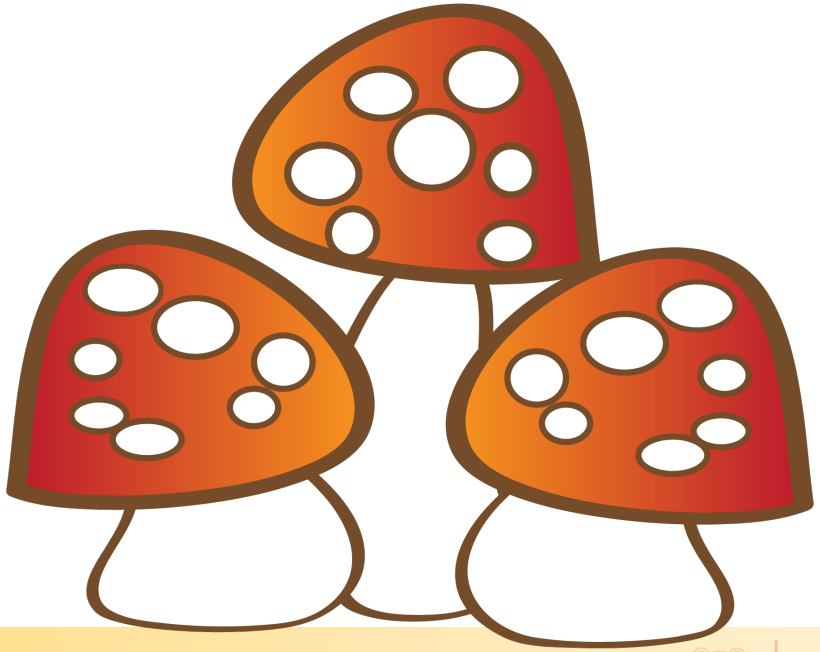

JufMich

6 + 10 = 16

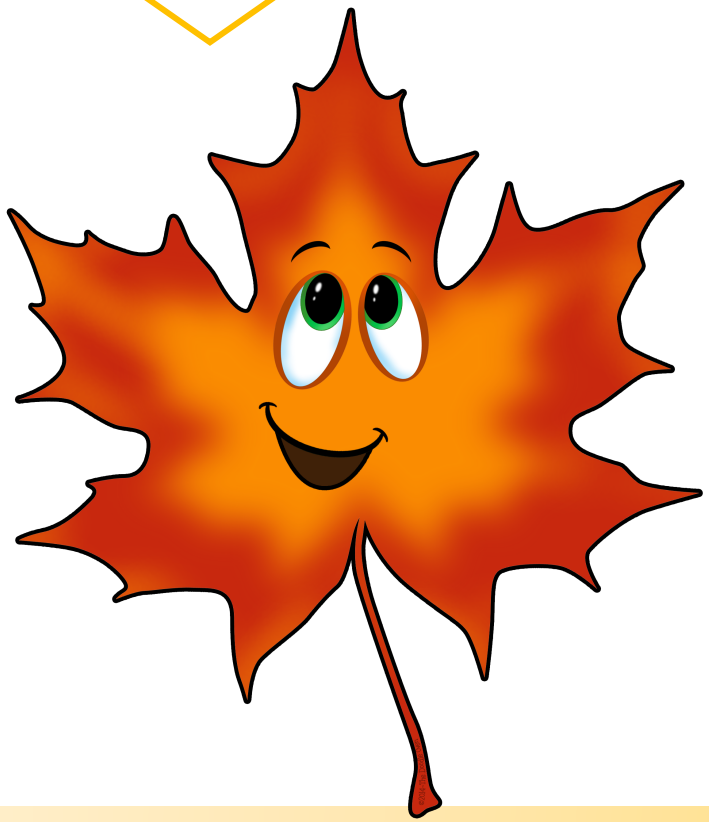

16 – 10 = 7

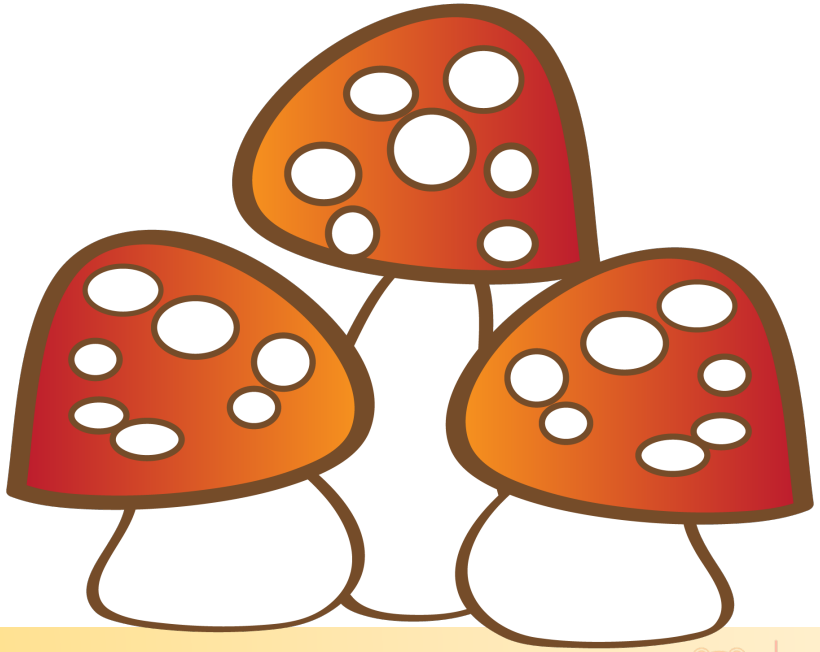

JufMich

15 – 4 = 12

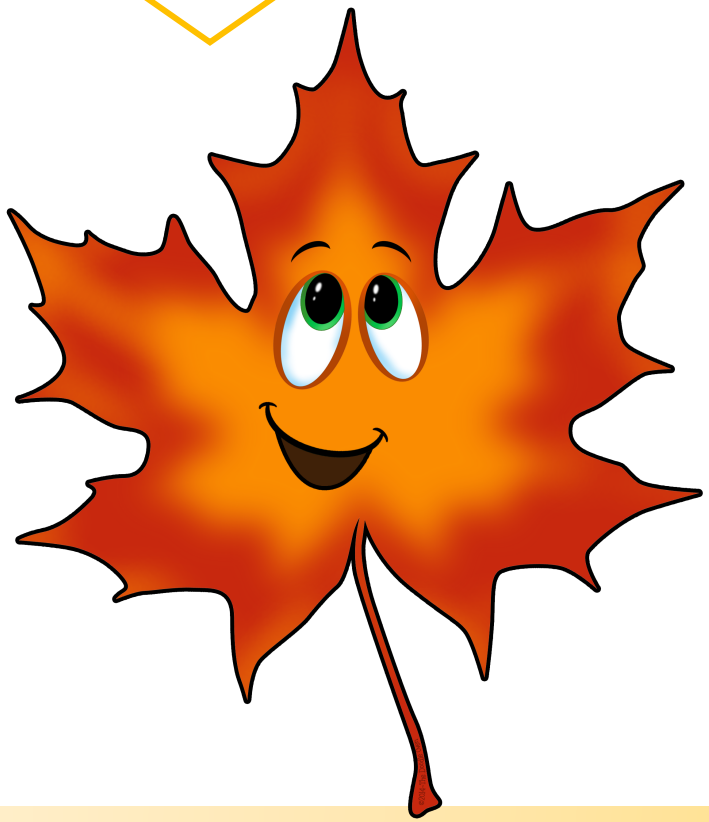

15 – 4 = 11

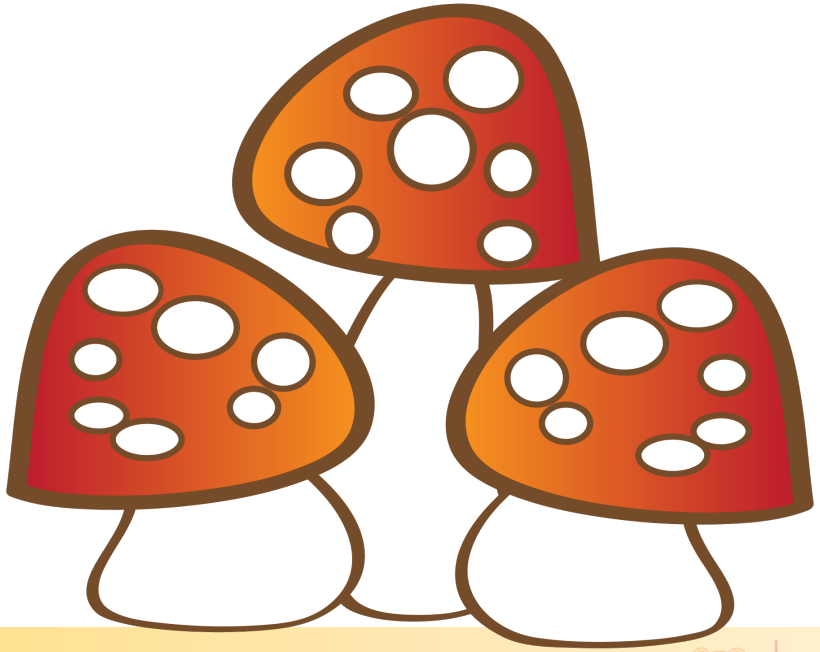

JufMich

16 + 2 = 17

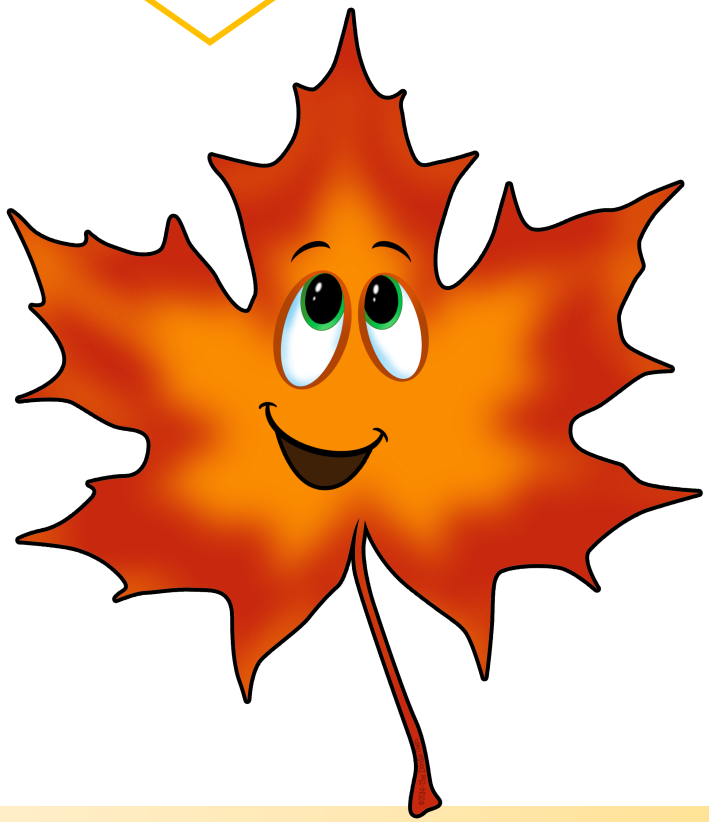

15 + 5 = 20

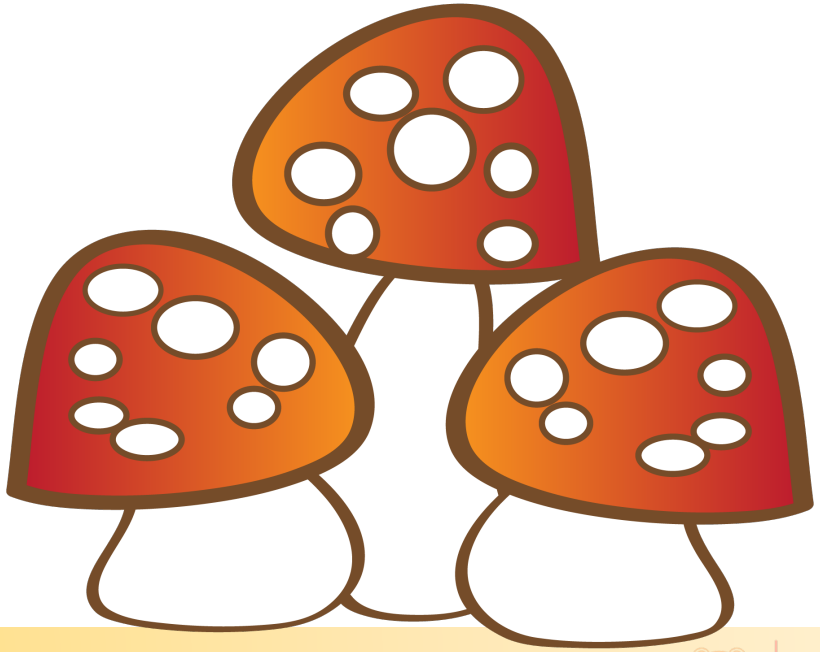

JufMich

17 – 6 = 11

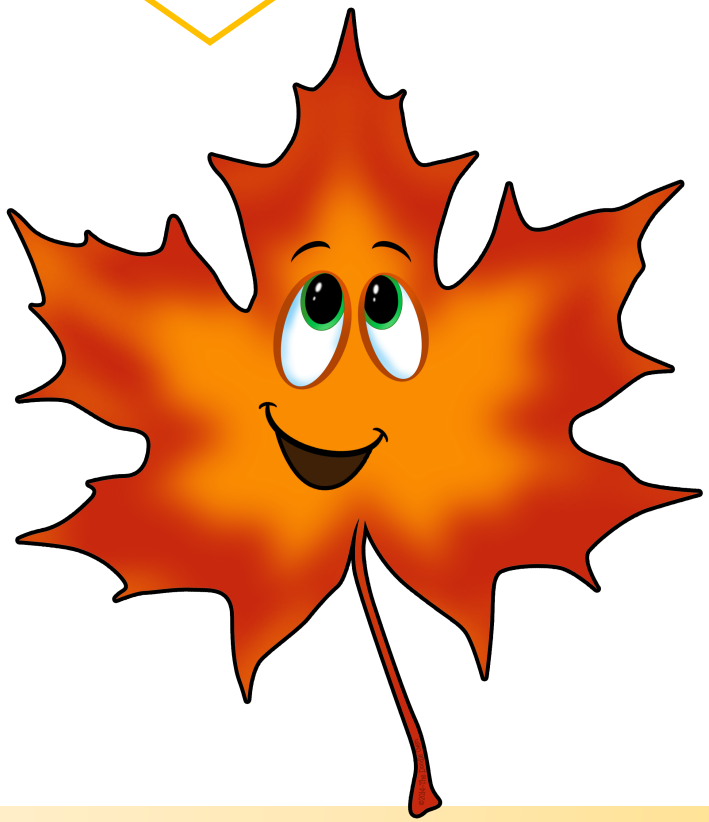

11 + 6 = 18

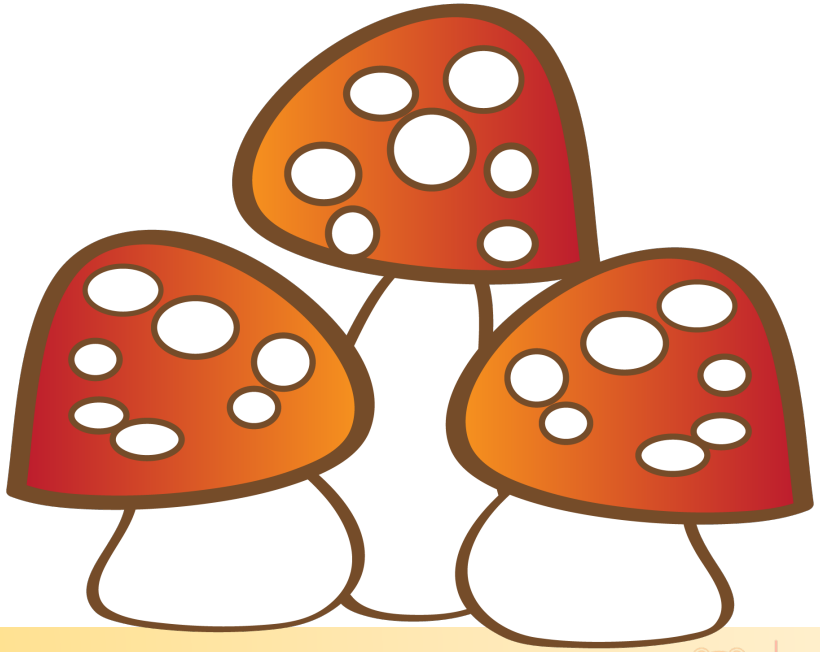

JufMich

7 + 7 = 15

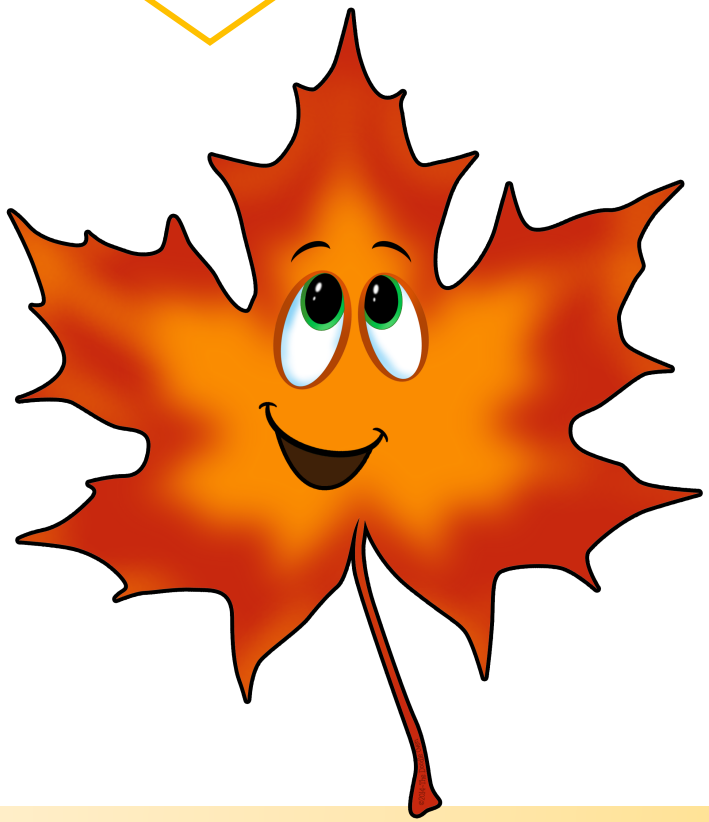

7 + 7 = 14

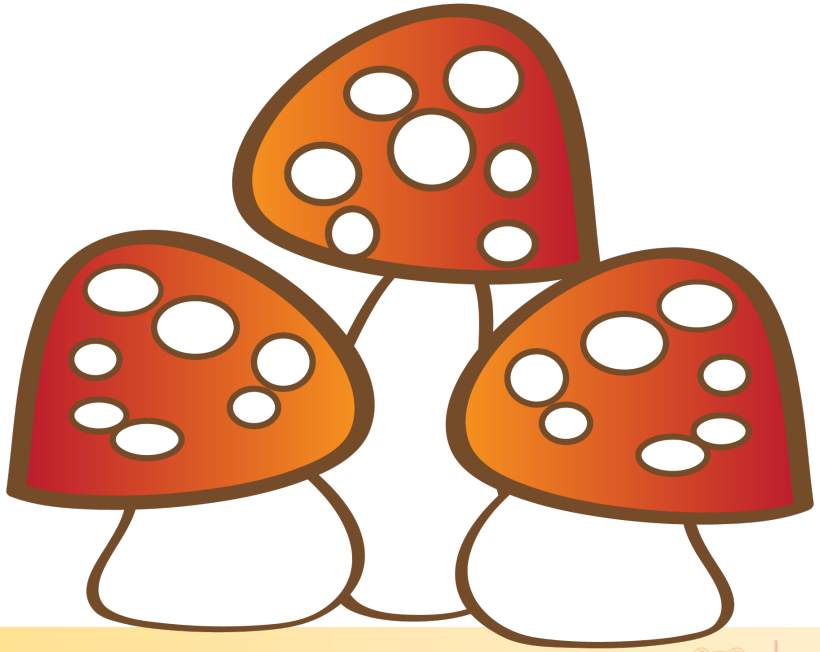

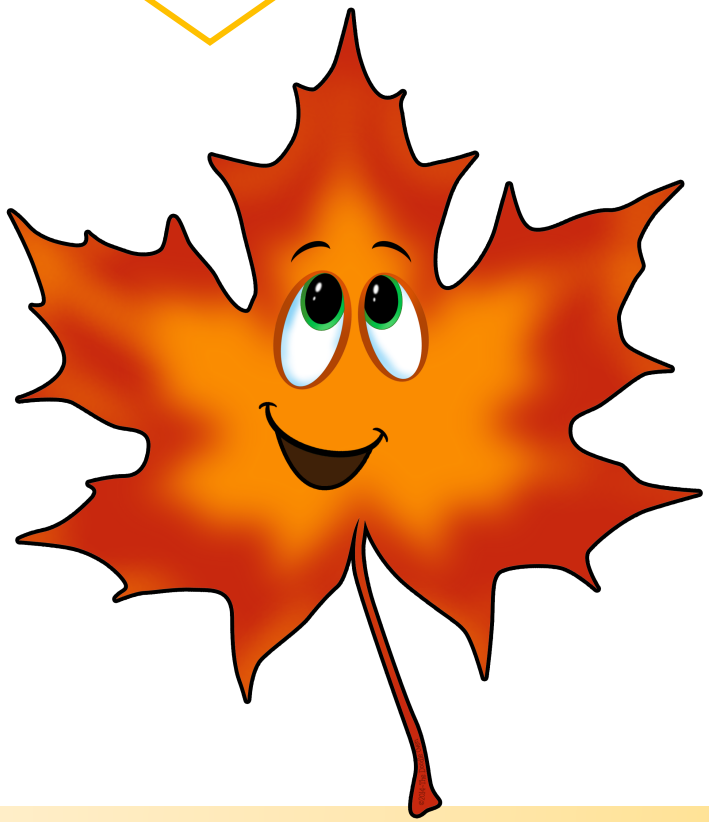

JufMich

19 – 7 = 13

19 – 5 = 14

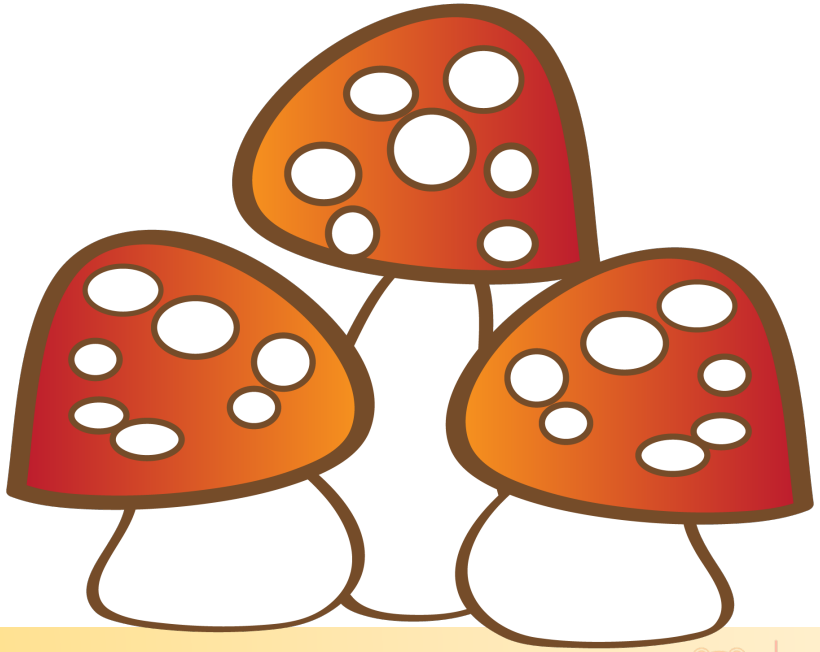

JufMich

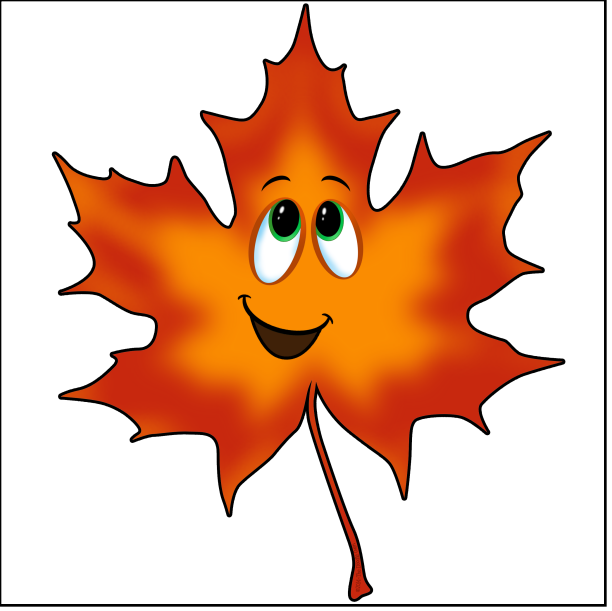
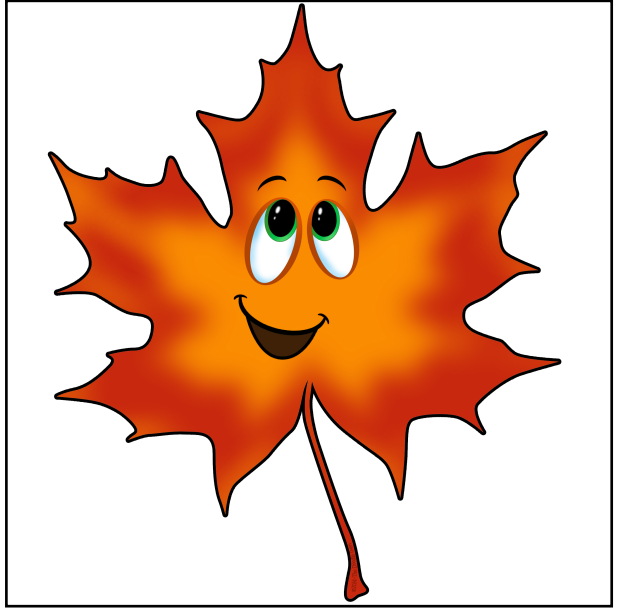
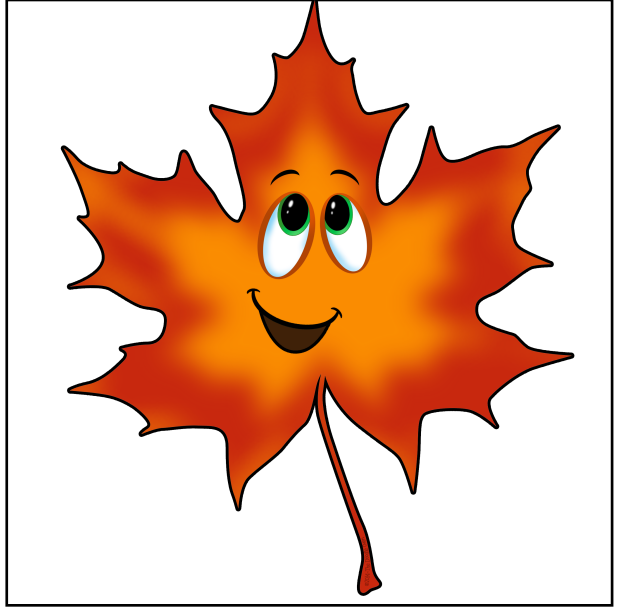
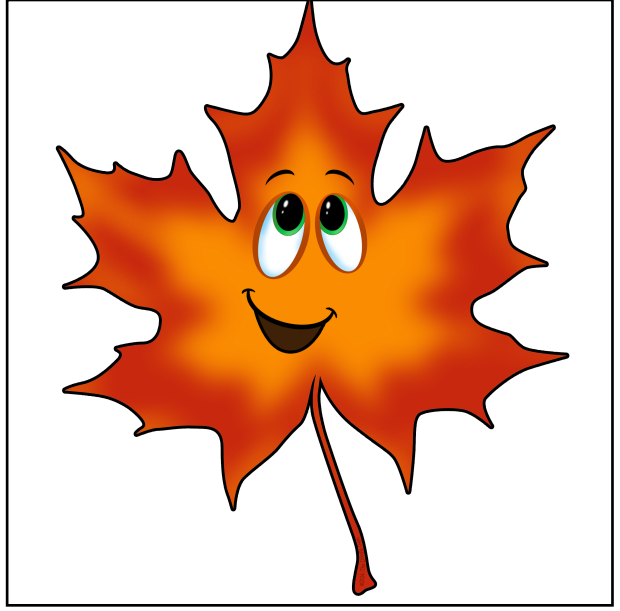
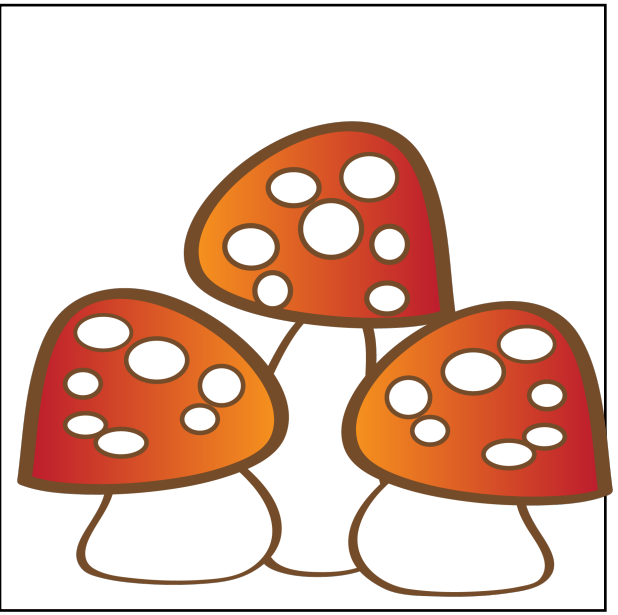
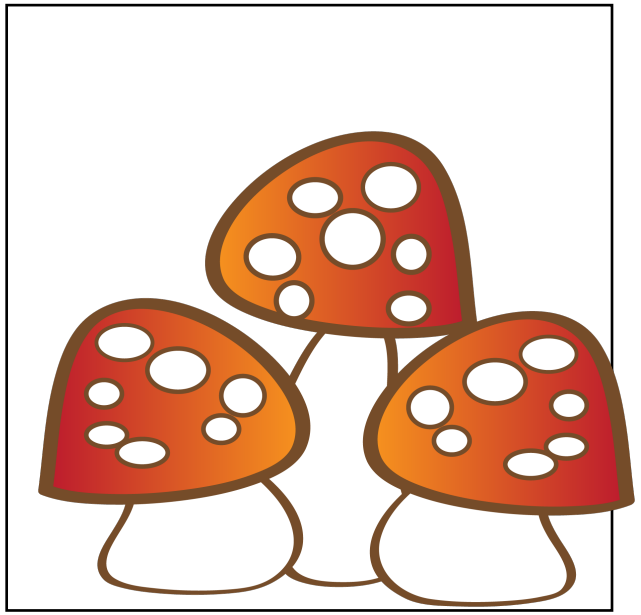
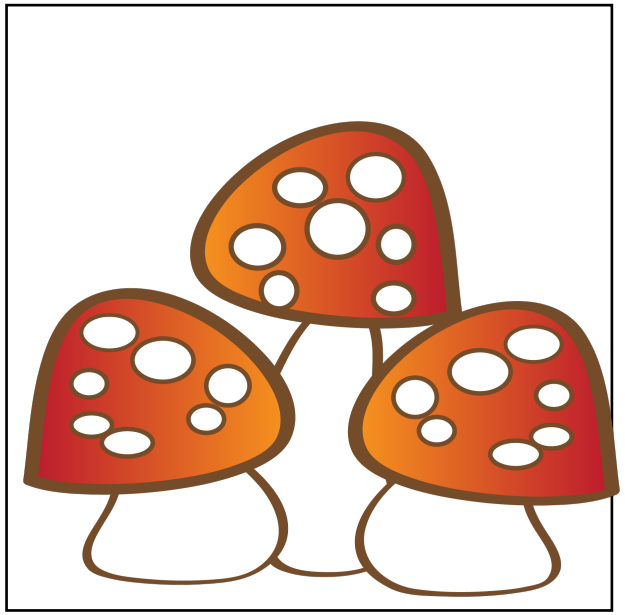
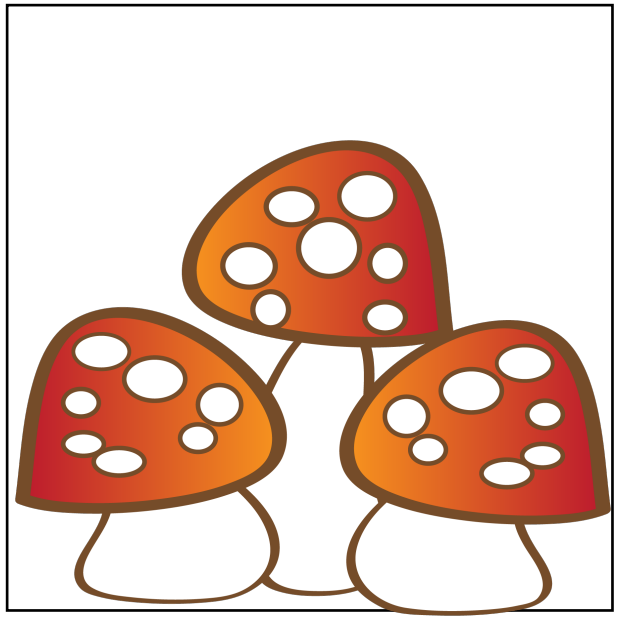